ESCOLA _____ DATA:_____/_____/_____

PROF:_____ TURMA:_____

NOME:_____

acessaber

Represente as horas nos relógios abaixo

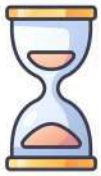

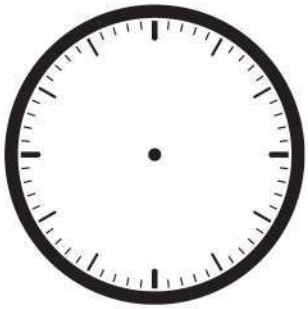

3:00

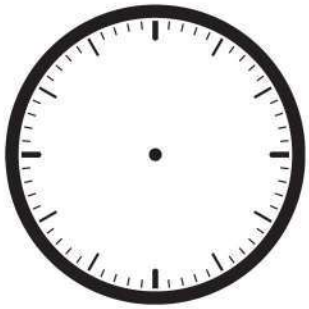

4:00

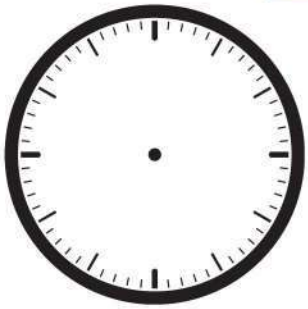

9:00

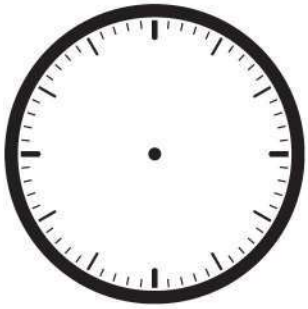

12:00

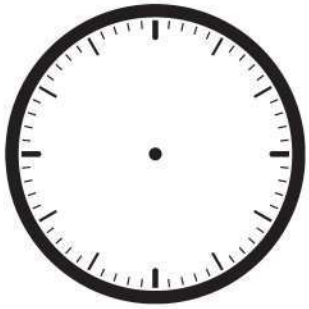

6:00

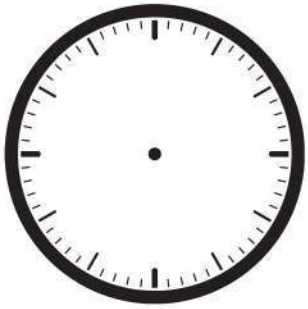

11:00

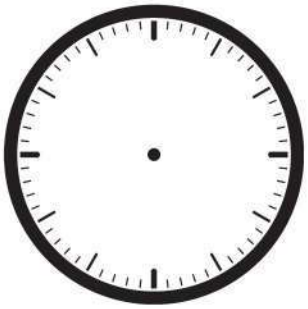

7:00

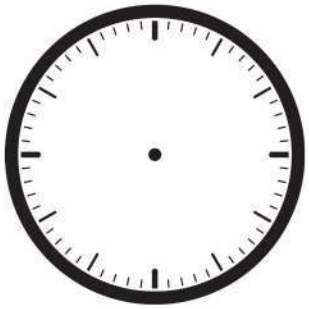

1:00

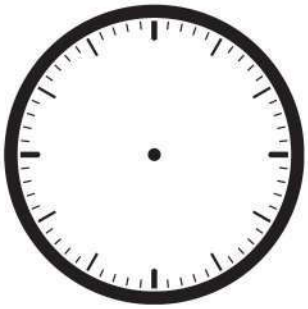

2:00

ESCOLA _____ DATA: ____/____/____

PROF: _____ TURMA: _____

NOME: _____

acessaber

Escreva as horas nos relógios abaixo:

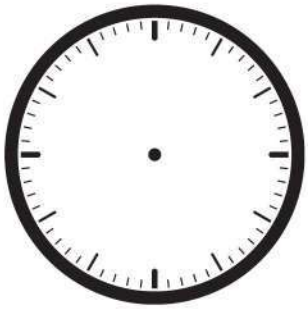

1:30

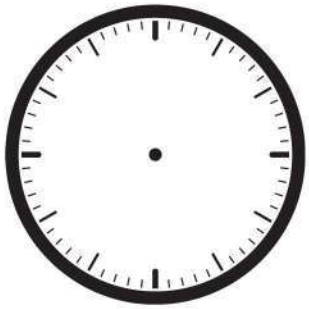

12:30

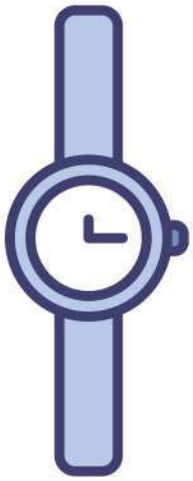

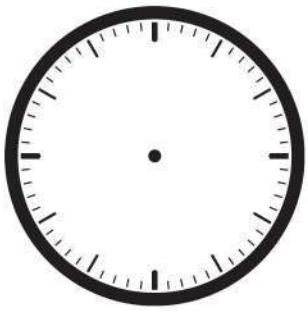

2:30

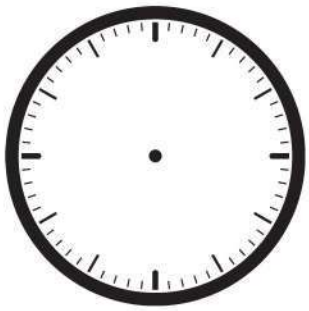

6:30

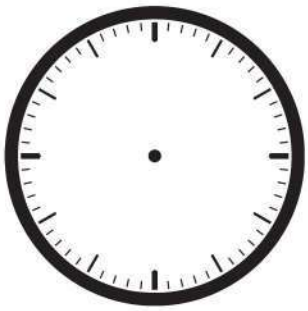

9:30

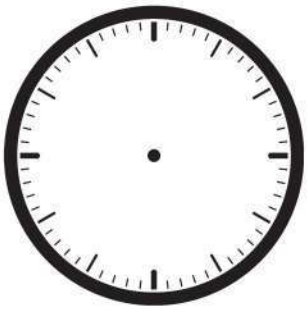

7:30

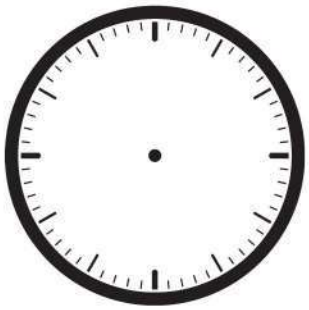

11:30

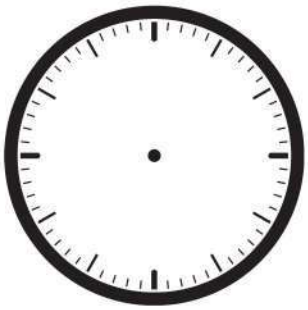

10:30

ESCOLA _____ DATA:_____/_____/_____

PROF:_____ TURMA:_____

NOME:_ _____

acessaber

Registre as horas embaixo de cada relógio

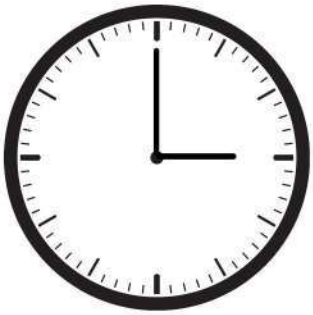

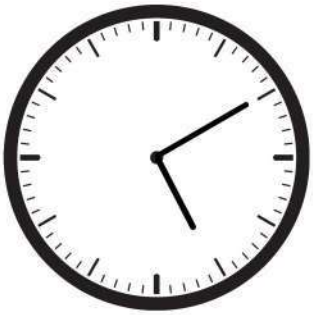

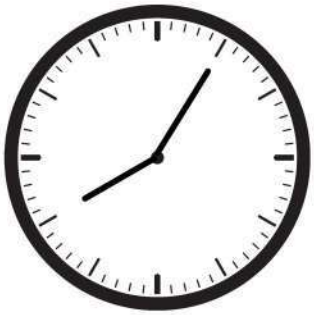

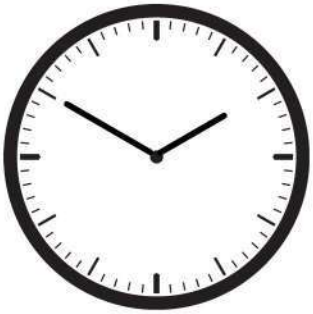

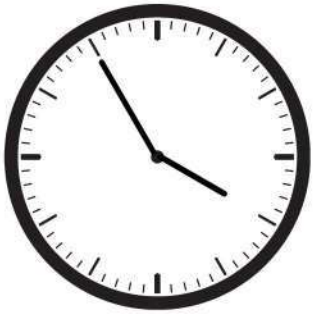

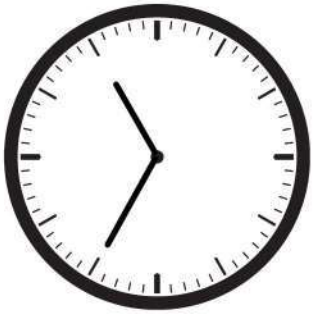

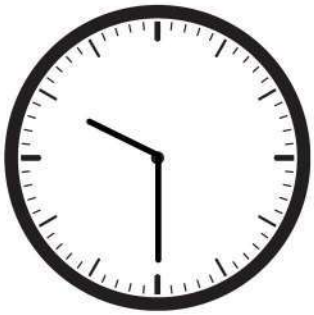

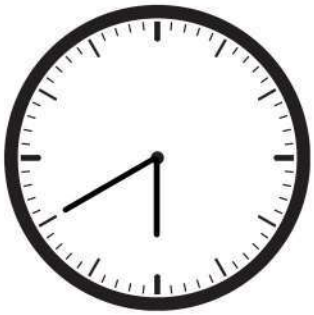

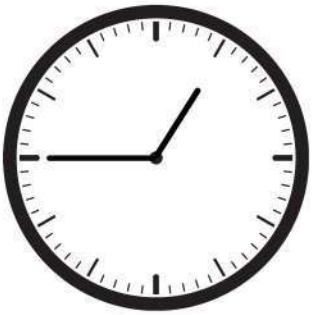

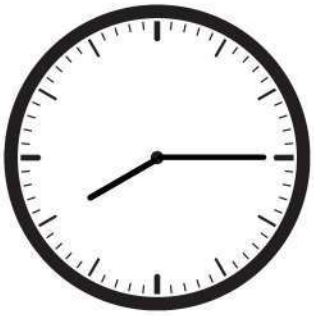

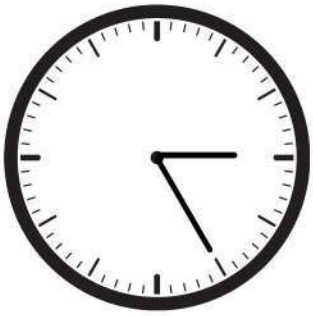

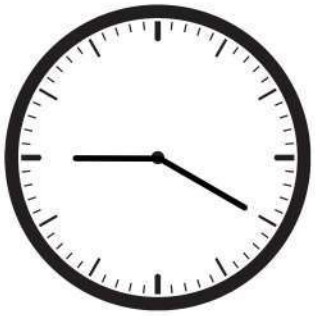

ESCOLA _____ DATA: ____/____/____

PROF: _____ TURMA: _____

NOME: _____

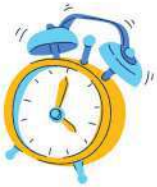

AS HORAS

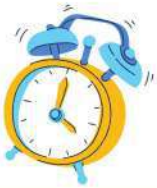

1) Observe os os ponteiros do relógio e registre a hora correta abaixo.

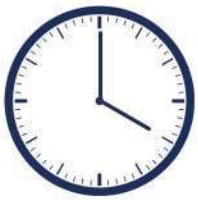

_____

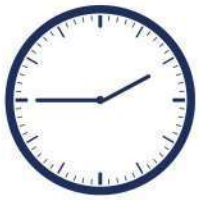

_____

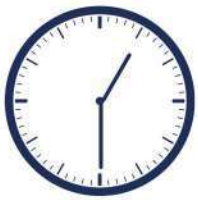

_____

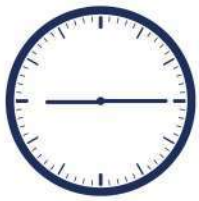

_____

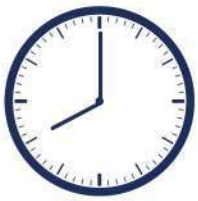

_____

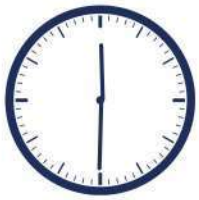

_____

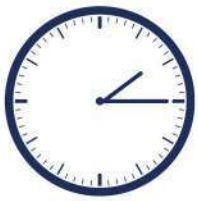

_____

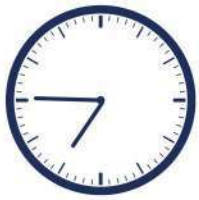

_____

2)

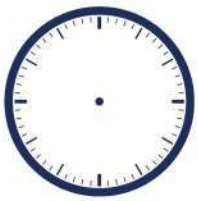

Observe as horas e desenhe os ponteiros do relógio.

3:45

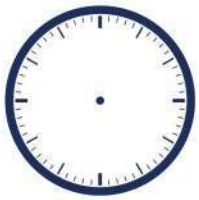

7:30

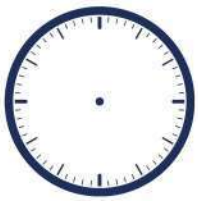

1:15

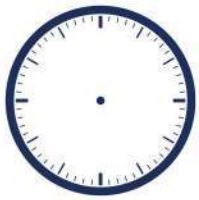

6:00

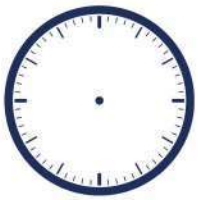

11:30

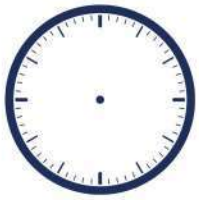

2:45

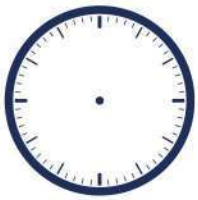

8:15

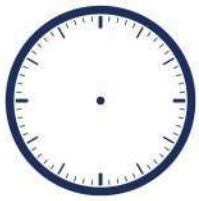

10:45

ESCOLA _____ DATA:_____/_____/_____

PROF:_____ TURMA:_____

NOME:_____

acessaber

Ligue o relógio a hora correspondente

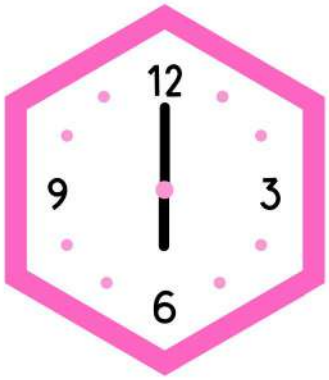

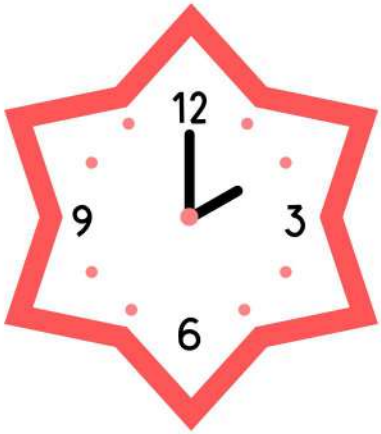

4:00

10:00

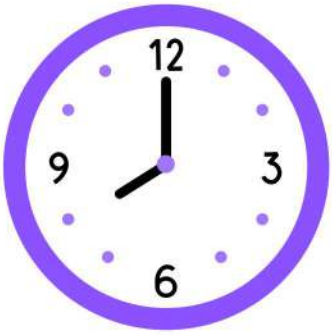

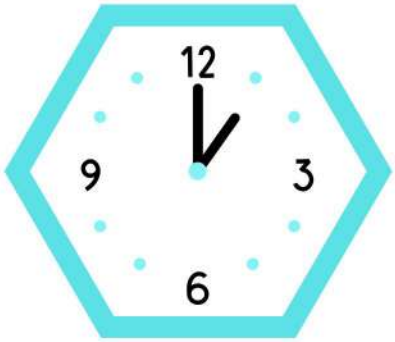

8:00

6:00

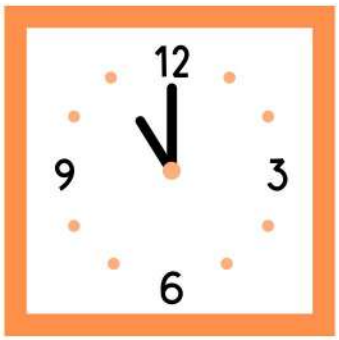

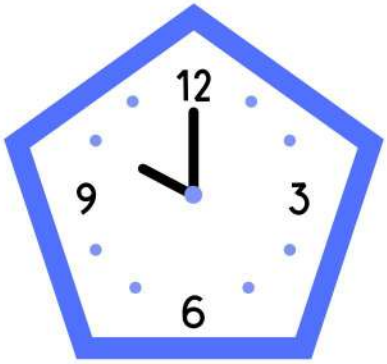

1:00

11:00

3:00

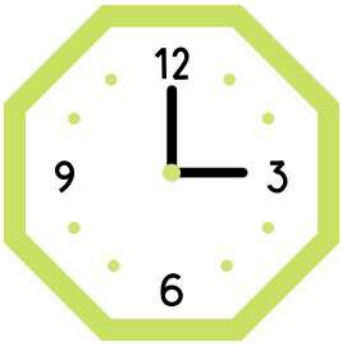

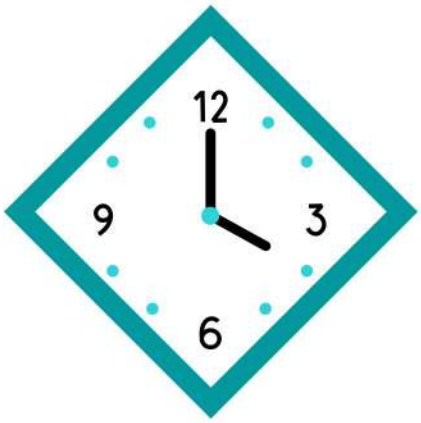

2:00