ESCOLA _____DATA:_____/_____/_____

PROF:_____TURMA:_____

NOME:_____

RESOLVA E REGISTRE

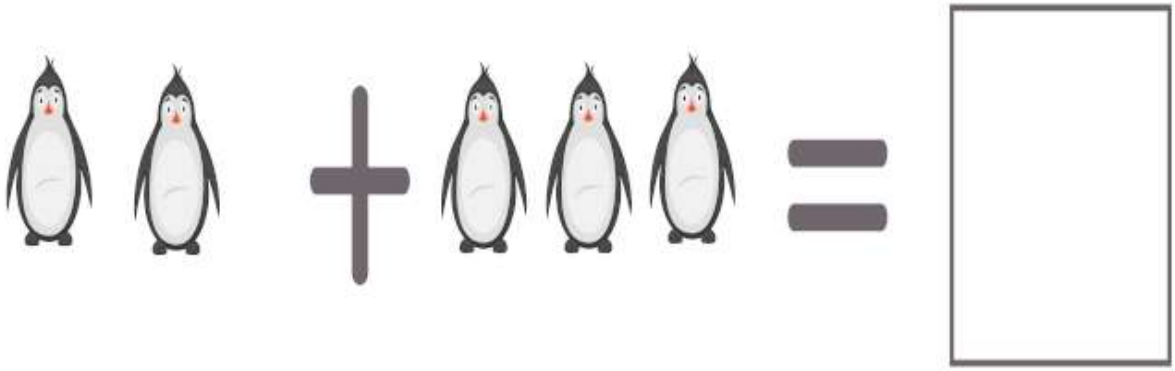

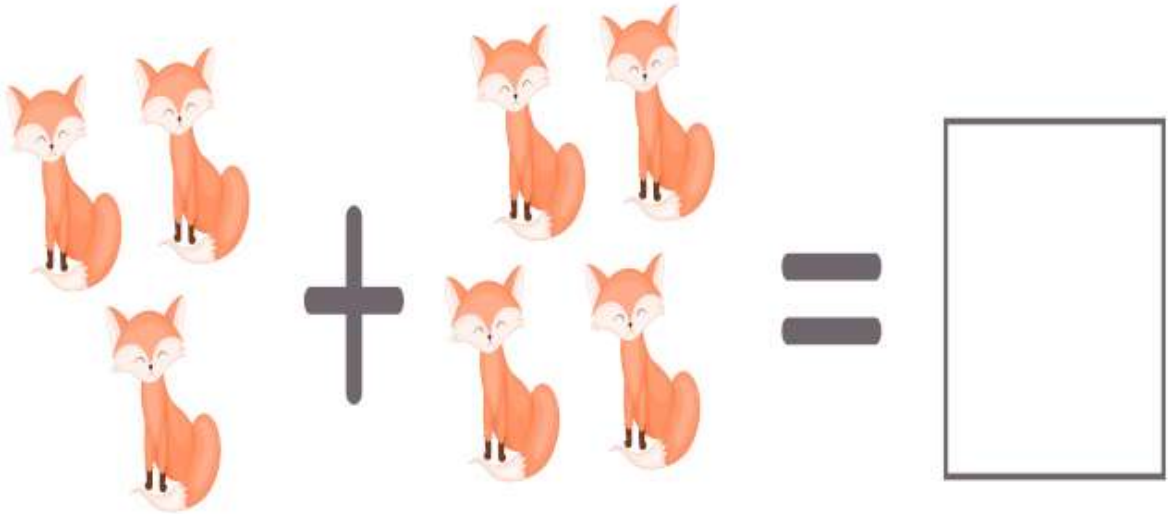

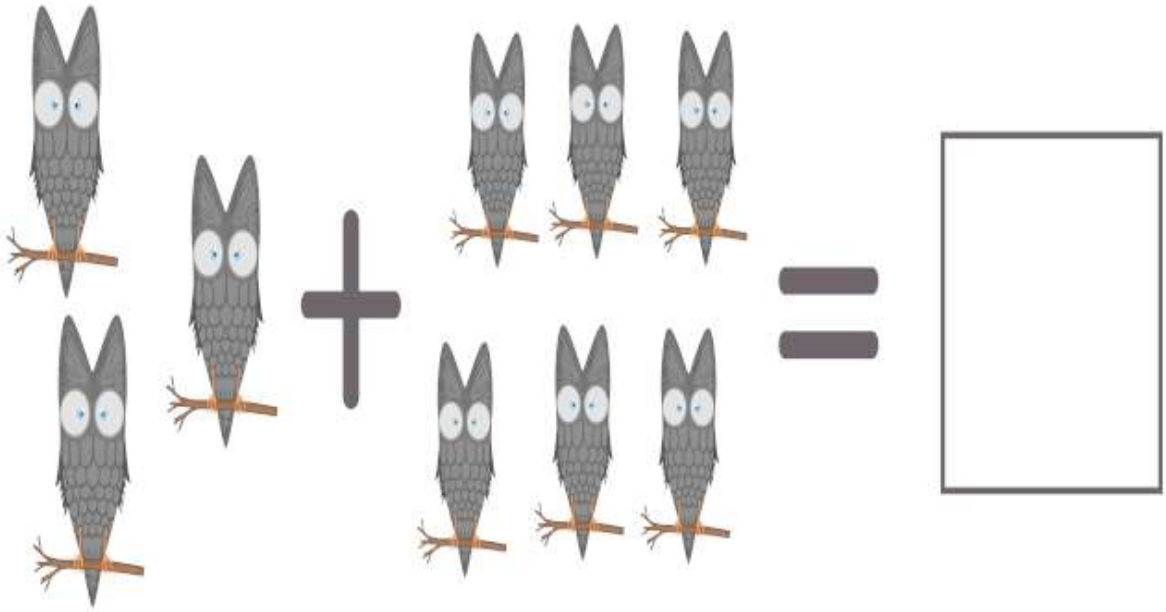

ESCOLA _____DATA:_____/_____/_____

PROF:_____TURMA:_____

NOME:_____

RESOLVA E REGISTRE

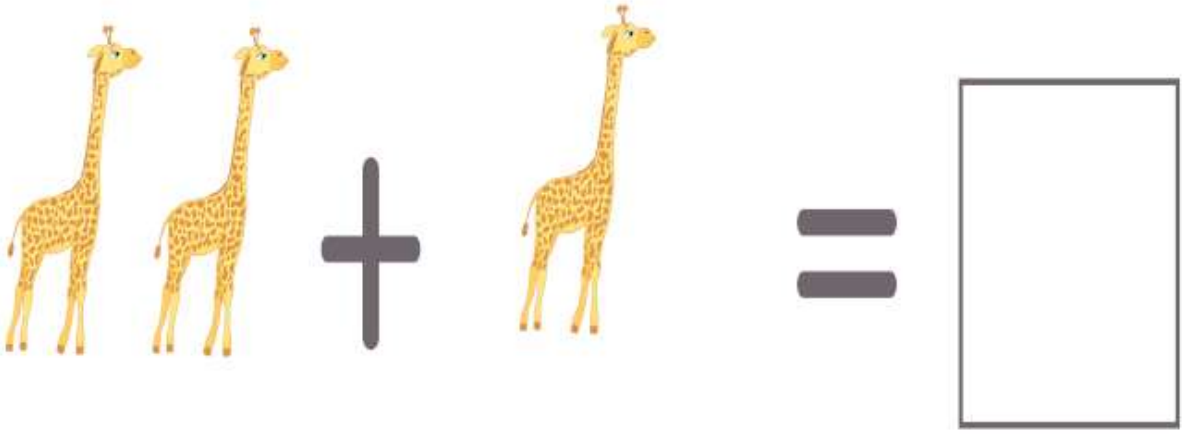

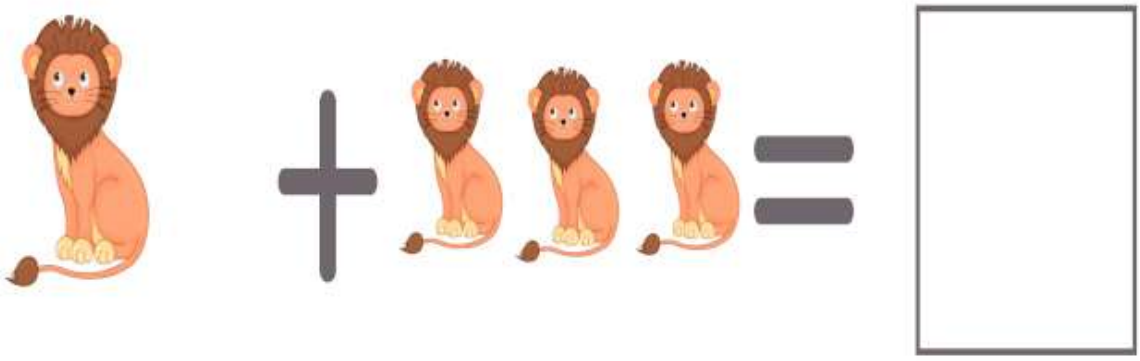

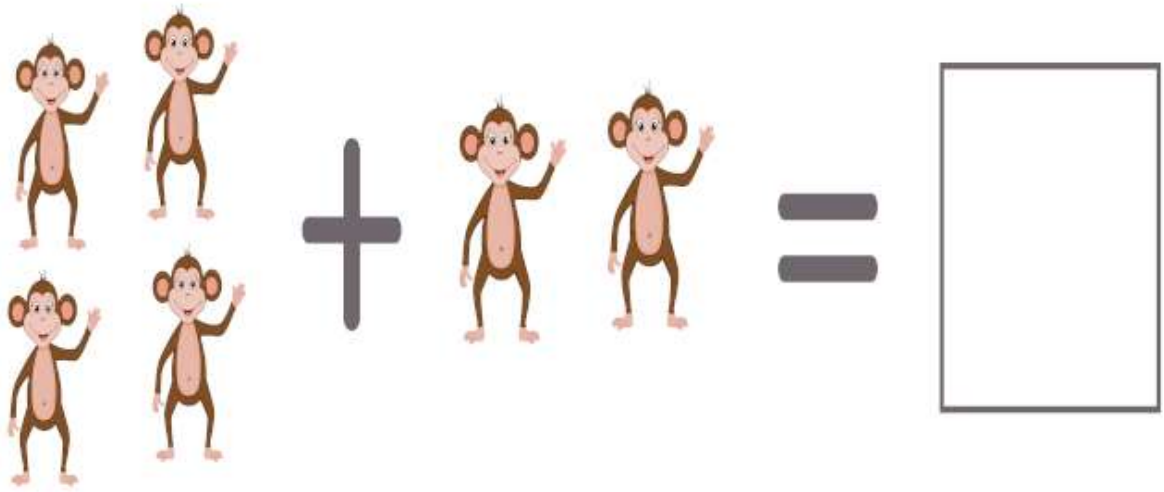

ESCOLA _____DATA:_____/_____/_____

PROF:_____TURMA:_____

NOME:_____

RESOLVA E REGISTRE

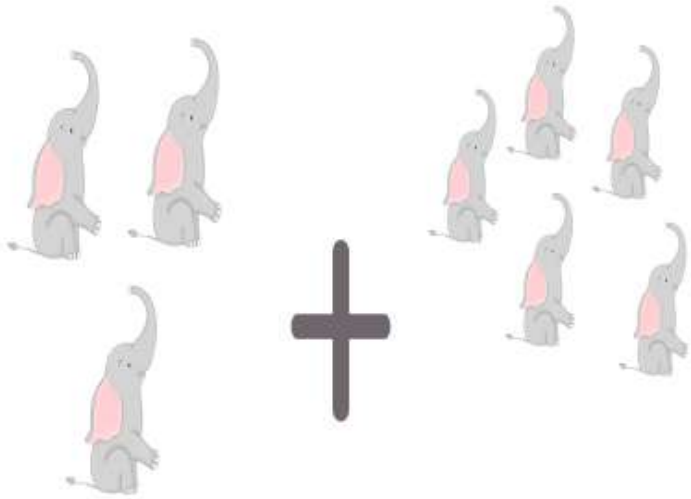

+ = ☐

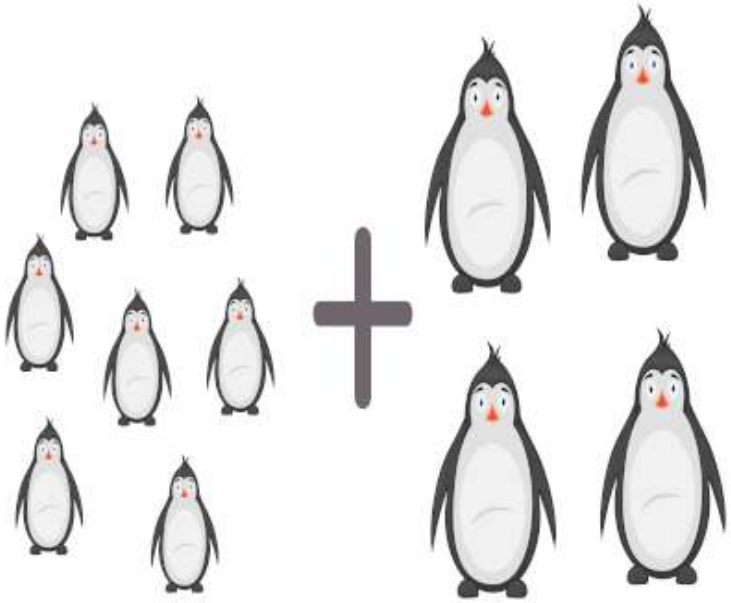

+ = ☐

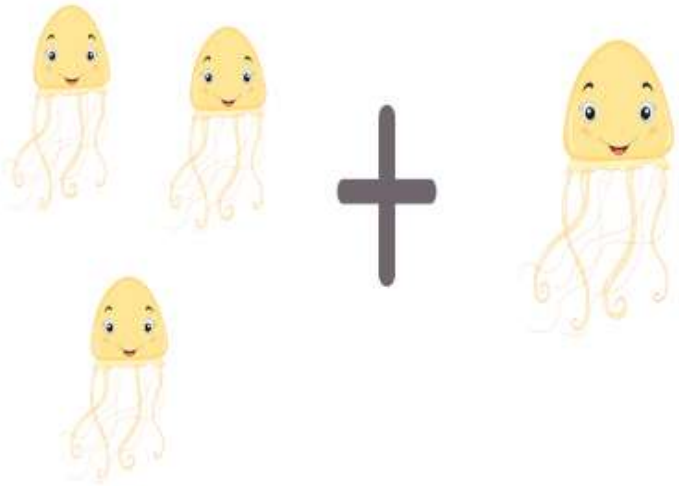

+ = ☐

ESCOLA _____DATA:_____/_____/_____

PROF:_____TURMA:_____

NOME:_____

RESOLVA E REGISTRE

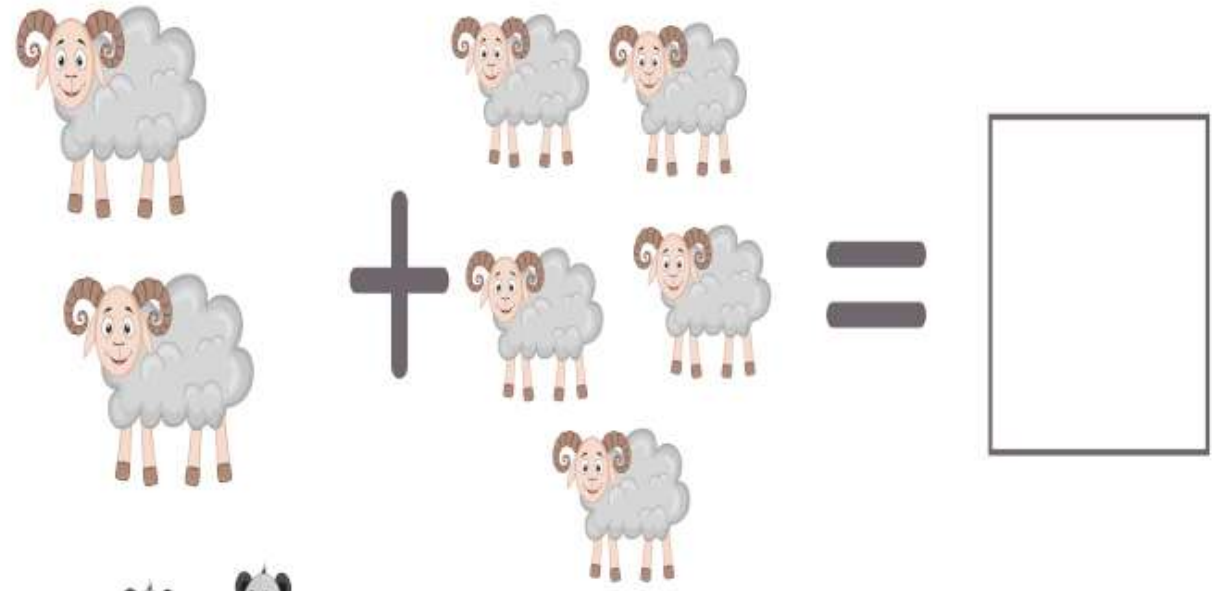

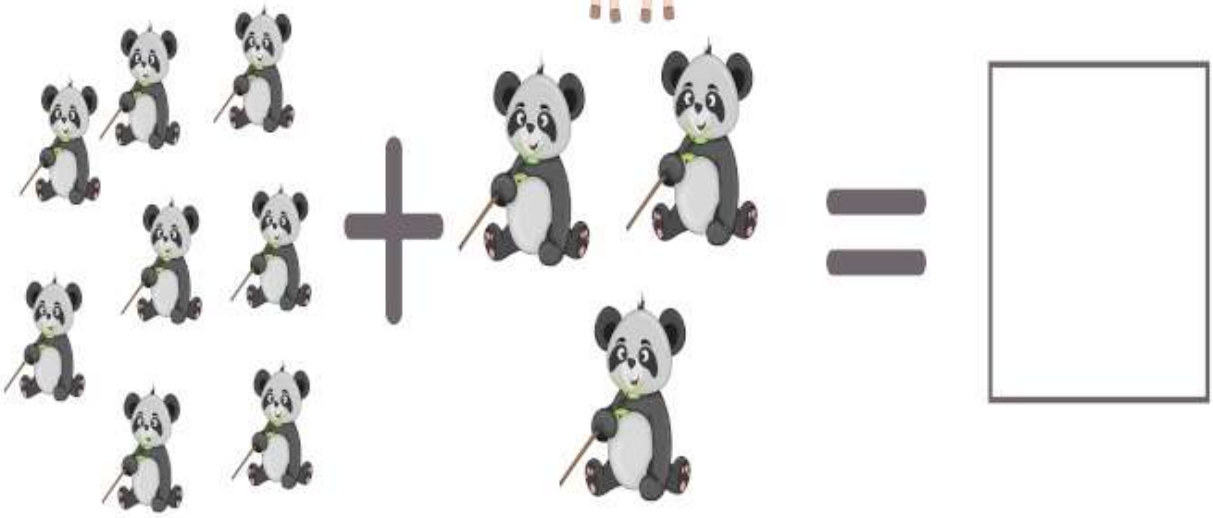

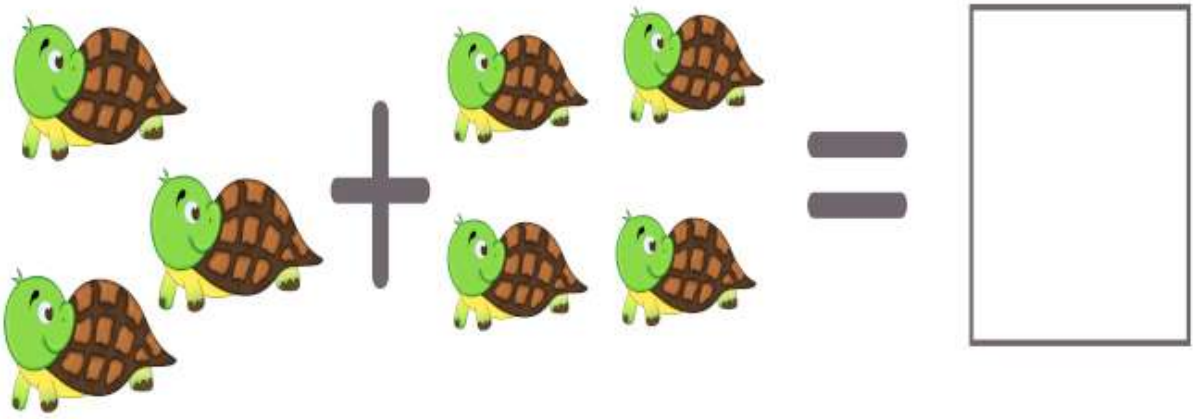

ESCOLA _____DATA:_____/_____/_____

PROF:_____TURMA:_____

NOME:_____

RESOLVA E REGISTRE

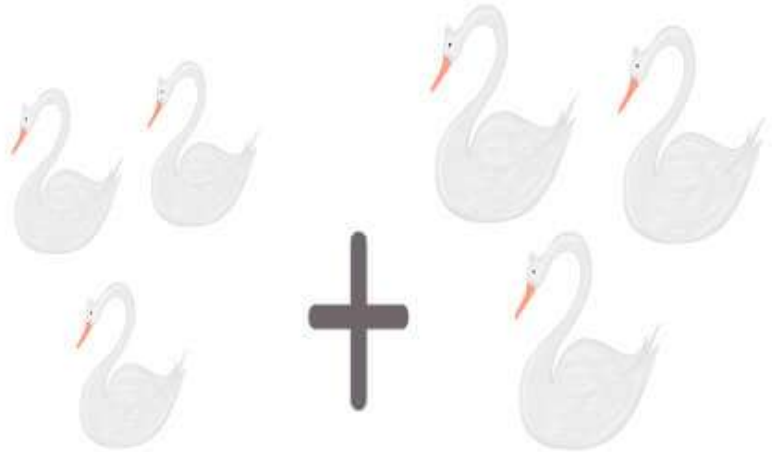

+ = ☐

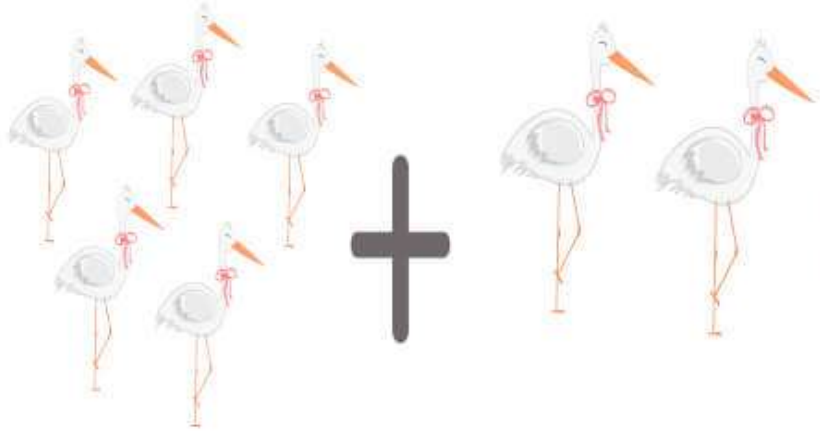

+ = ☐

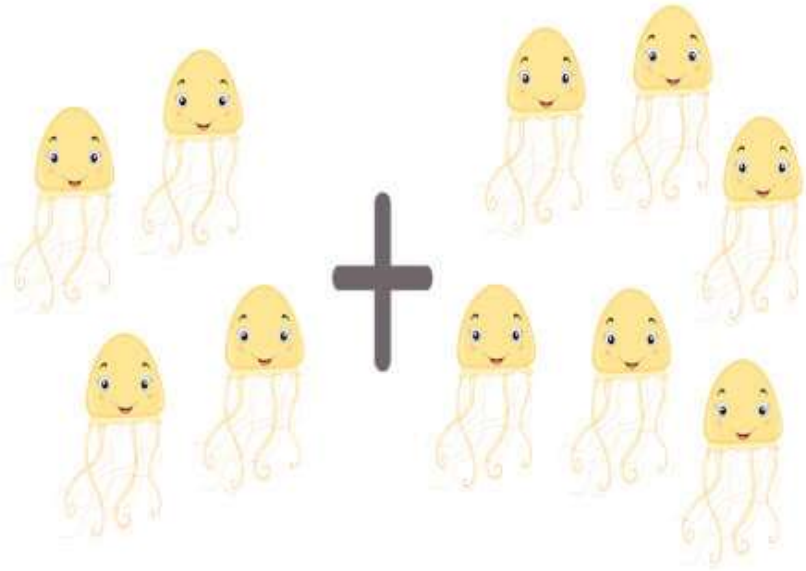

+ = ☐