Escola _____Data:_____/_____/_____

Prof:_____Turma:_____

Nome:_____

AVALIAÇÃO DIAGNÓSTICA – 1º ANO

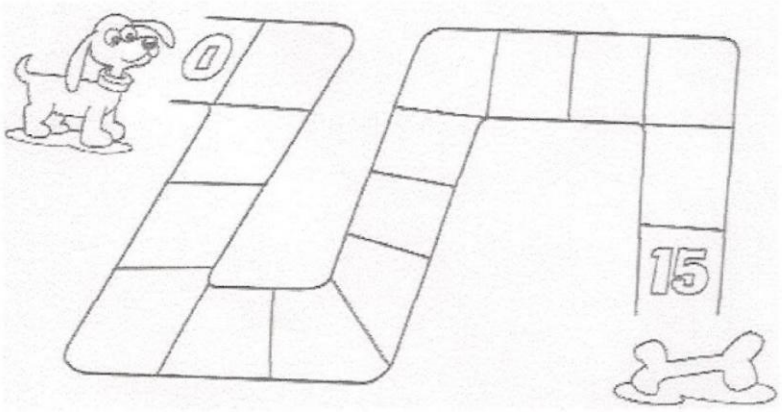

COMPLETE OS NÚMEROS QUE ESTIVEREM FALTANDO NA SEQUÊNCIA DE 0 A 15

ESCREVA OS VIZINHOS DE:

○ 2 ○ ○ 4 ○ ○ 6 ○

○ 7 ○ ○ 8 ○

PINTE APENAS OS NÚMEROS.

A B 2 C 3 D E 5

F 6 G 7 H 8 9 K

Nome:_____

AVALIAÇÃO DIAGNÓSTICA – 1º ANO

PINTE O AQUÁRIO QUE POSSUI MAIS PEIXES.

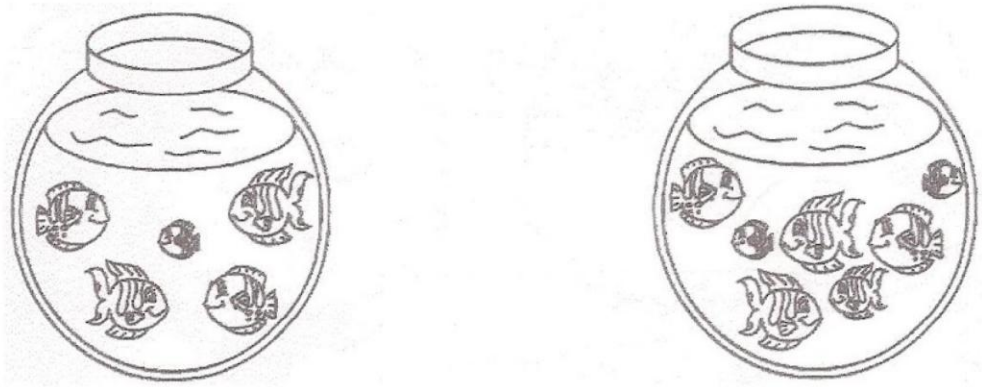

CONTORNE A CAIXA DE COR QUE POSSUI MENOS LÁPIS.

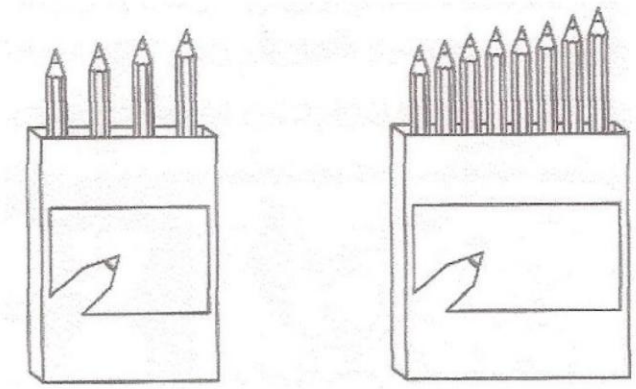

OBSERVE A CENA, CONTE E CALCULE.

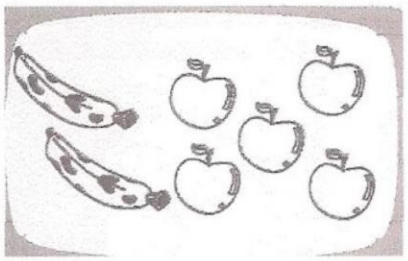

- ✓ QUANTAS BANANAS TÊM? _____
- ✓ QUANTAS MAÇÃS TÊM? _____

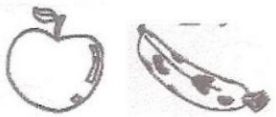

- ✓ O QUE TEM MAIS, BANANAS OU MAÇÃS?
- ✓ QUANTAS FRUTAS TÊM AO TODO? _____

Nome:_____

AVALIAÇÃO DIAGNÓSTICA – 1º ANO

. ENCONTRE A SEQUÊNCIA CERTA E LEVE O RATO ATÉ O QUEIJO.

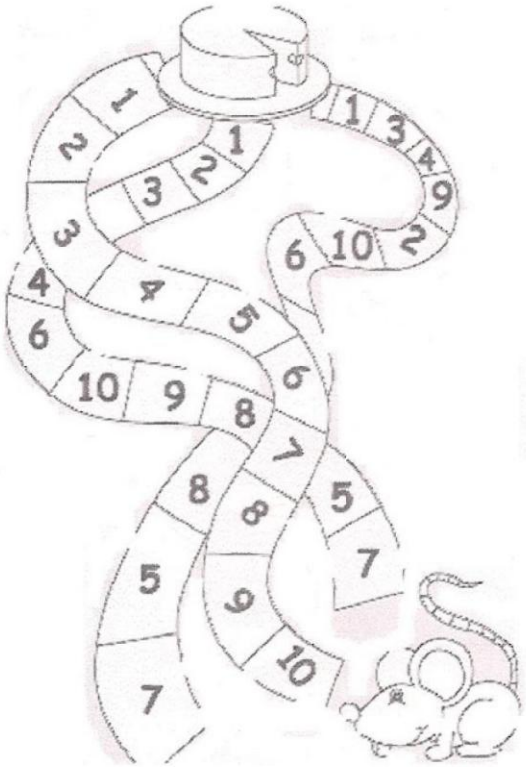

CONTE AS QUANTIDADES DE BOLINHAS EM CADA DADO. REGISTRE-AS.

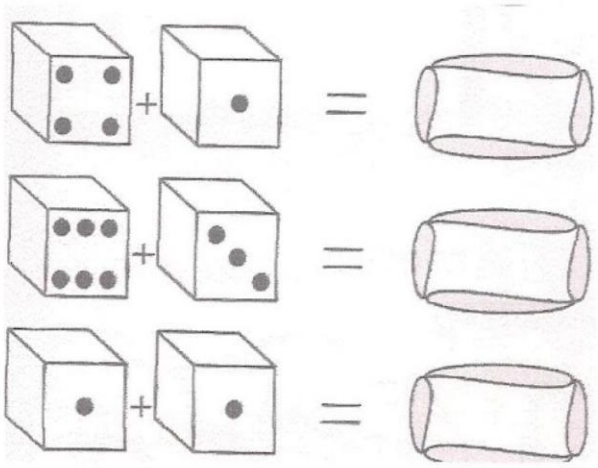

. VOCÊ GOSTOU DAS ATIVIDADES?

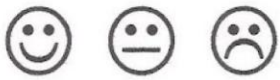

ESCOLHA A CARINHA E PINTE.

Nome:_____

AVALIAÇÃO DIAGNÓSTICA – 1º ANO

8-

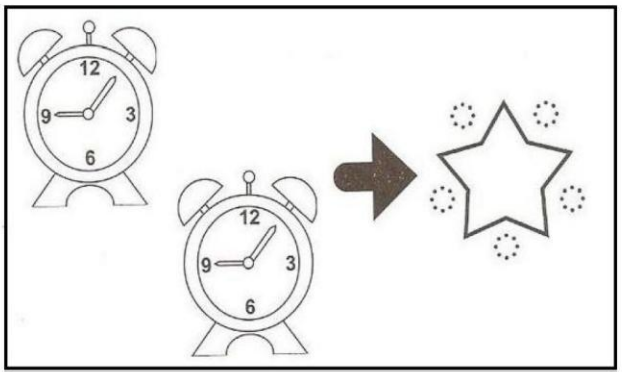

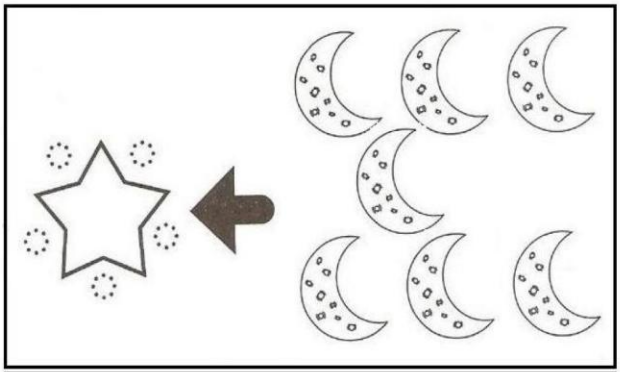

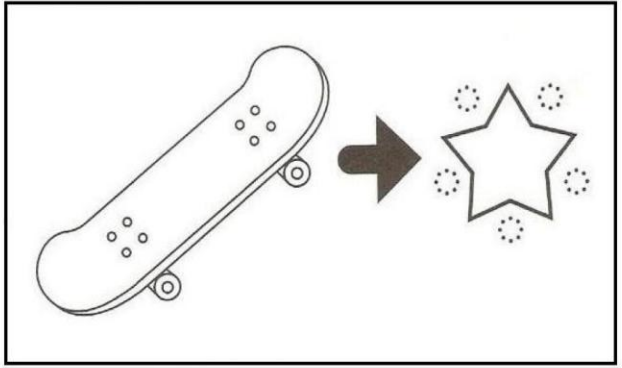

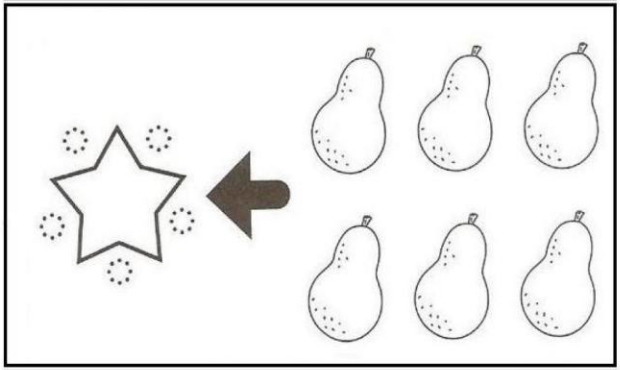

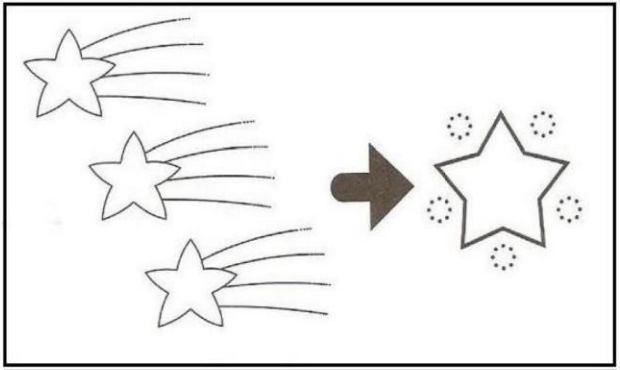

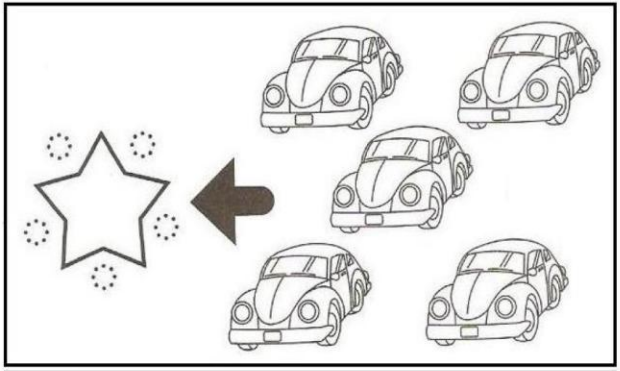

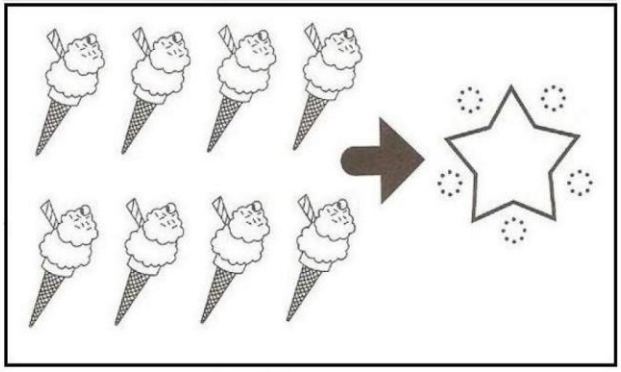

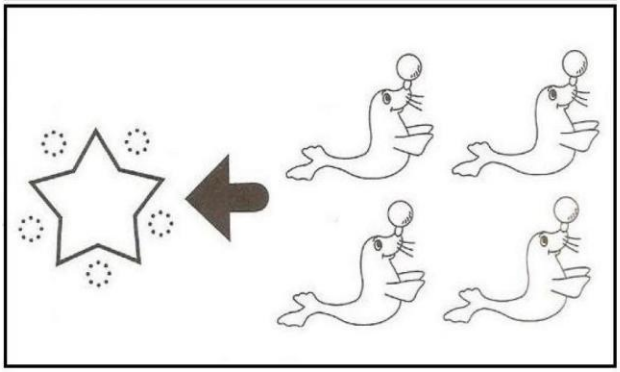

ESCREVA O NUMERAL CORRESPONDENTE:

9- COMPLETE A SEQUÊNCIA:

0 - 1 - 2 - _____ - _____ - _____ - _____ - _____ - ____ - _____ - _____.