ESCOLA _____DATA:_____/_____/_____

PROF:_____TURMA:_____

NOME:_____

Compreendendo a porcentagem

1) Represente as porcentagens abaixo:

a) 38%

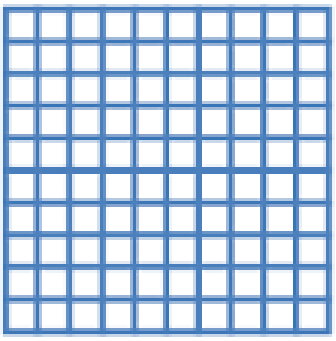

b) 29%

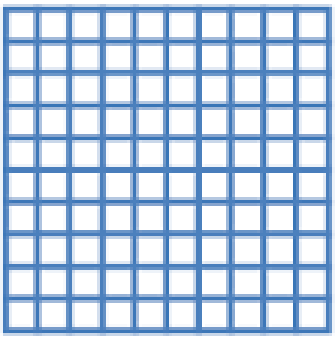

c) 74%

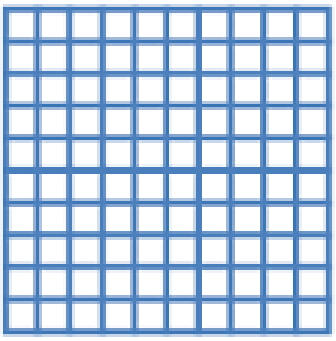

d) 41%

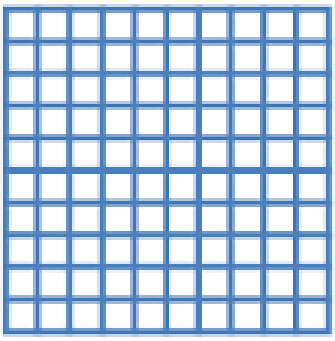

e) 54%

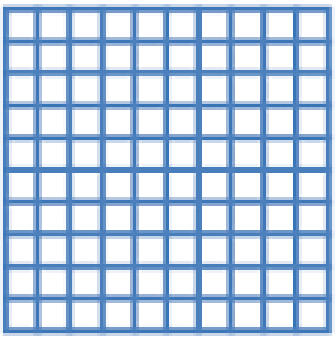

f) 67%

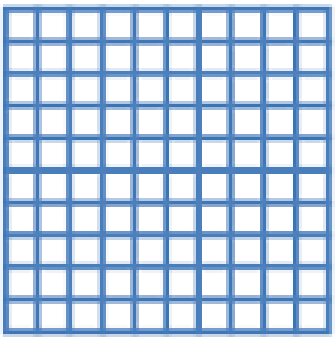

2) Escreva as porcentagens abaixo:

a) _____%

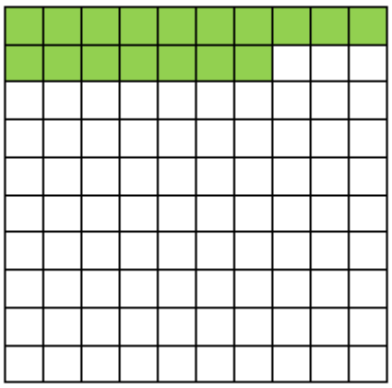

b) _____%

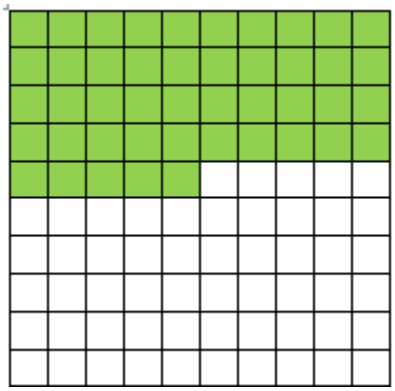

c) _____%

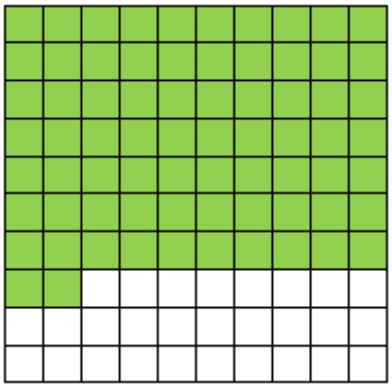

d) _____%

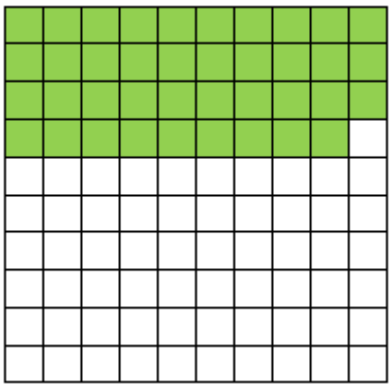

e) _____%

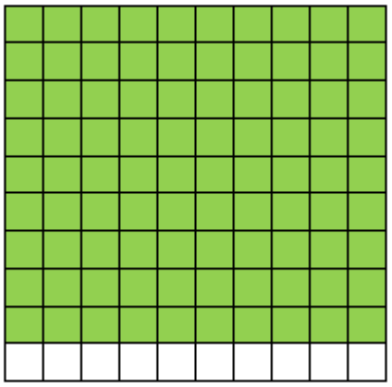

f) _____%

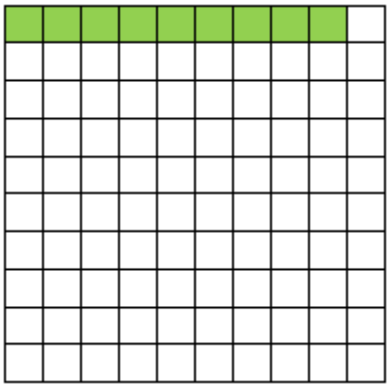