ESCOLA _____DATA:_____/_____/_____

PROF:_____TURMA:_____

NOME:_____

RISQUE O POTE QUE TEM MUITOS DOCES

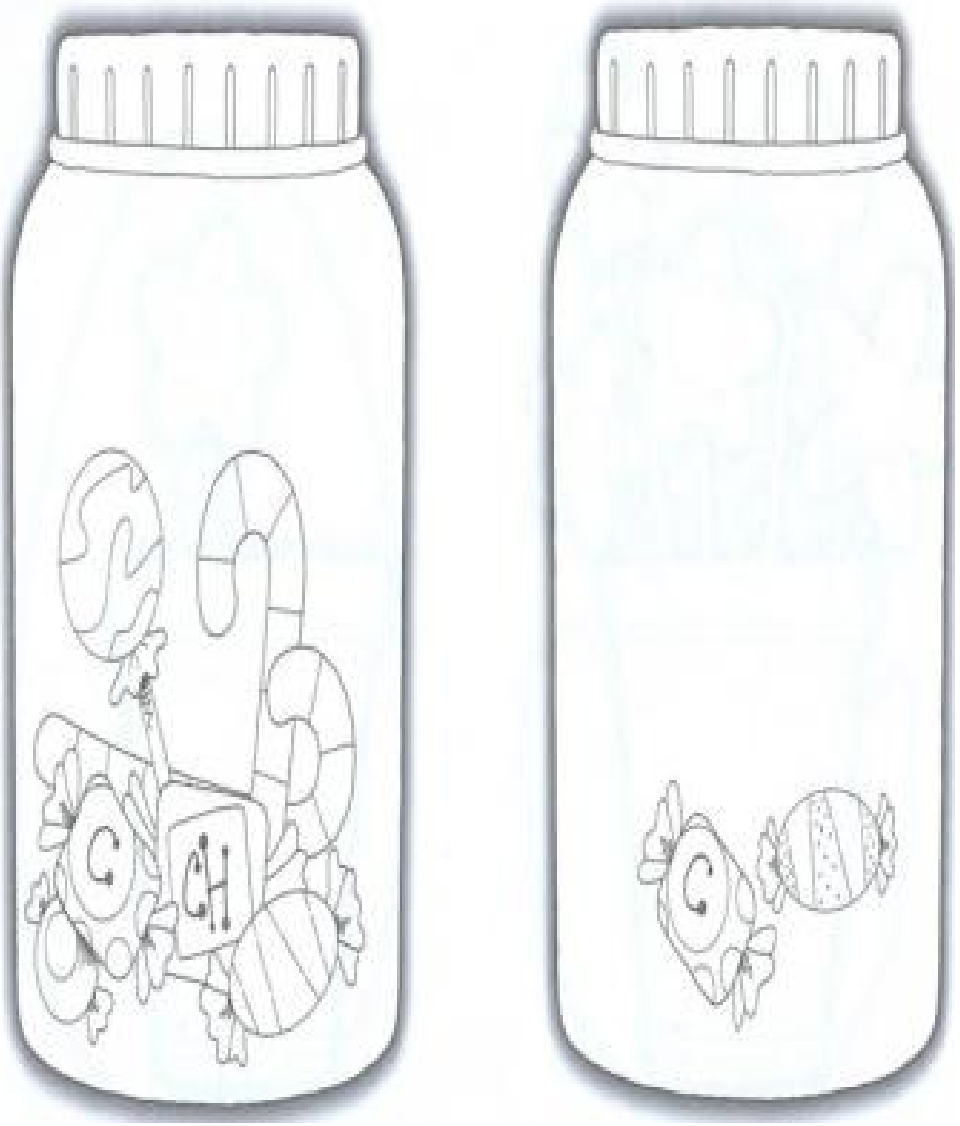

ESCOLA _____DATA:_____/_____/_____

PROF:_____TURMA:_____

NOME:_____

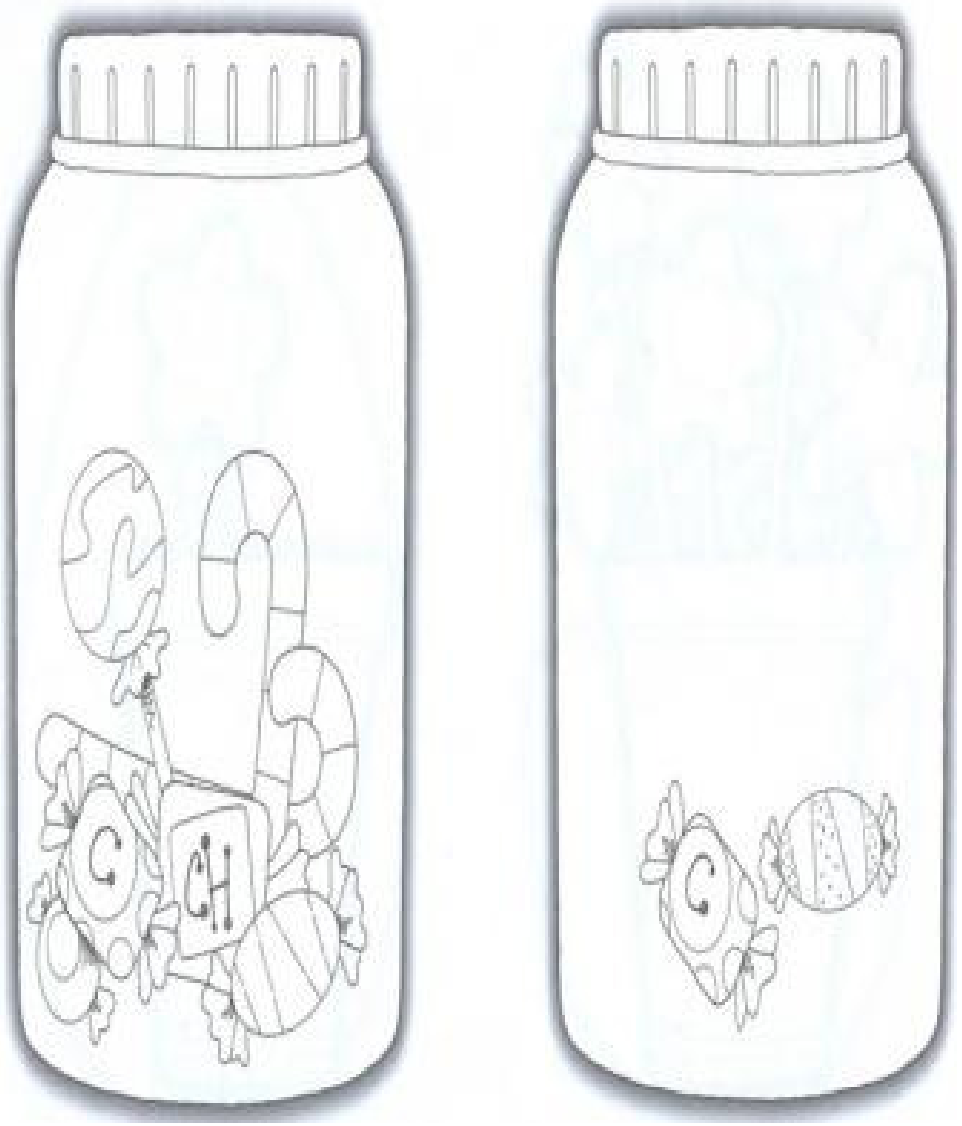

RISQUE O POTE QUE TEM MUITOS DOCES

www.acessaber.com.br

ESCOLA _____DATA:_____/_____/_____

PROF:_____TURMA:_____

NOME:_____

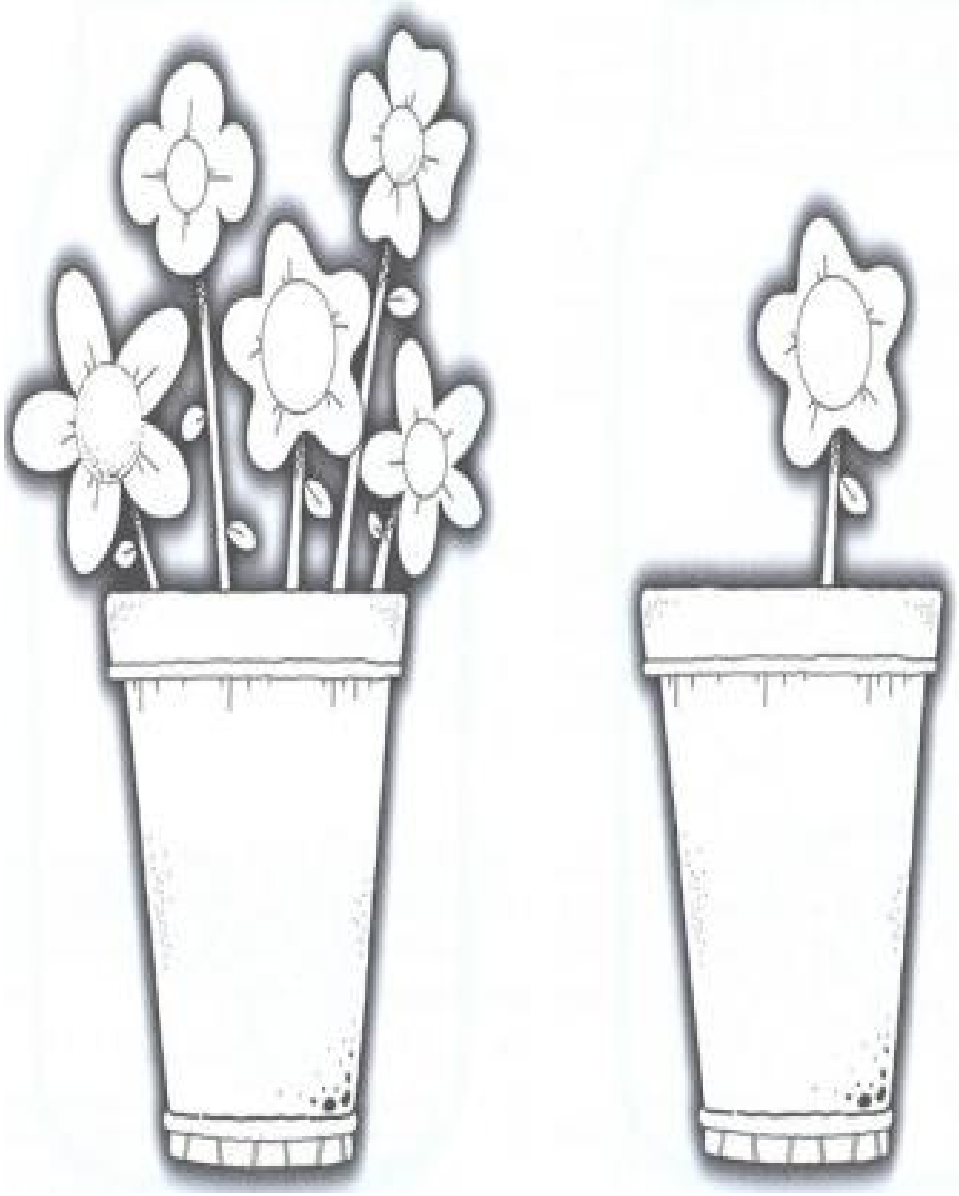

CIRCULE O VASO QUE TEM MAIS FLORES

ESCOLA _____DATA:_____/_____/_____

PROF:_____TURMA:_____

NOME:_____

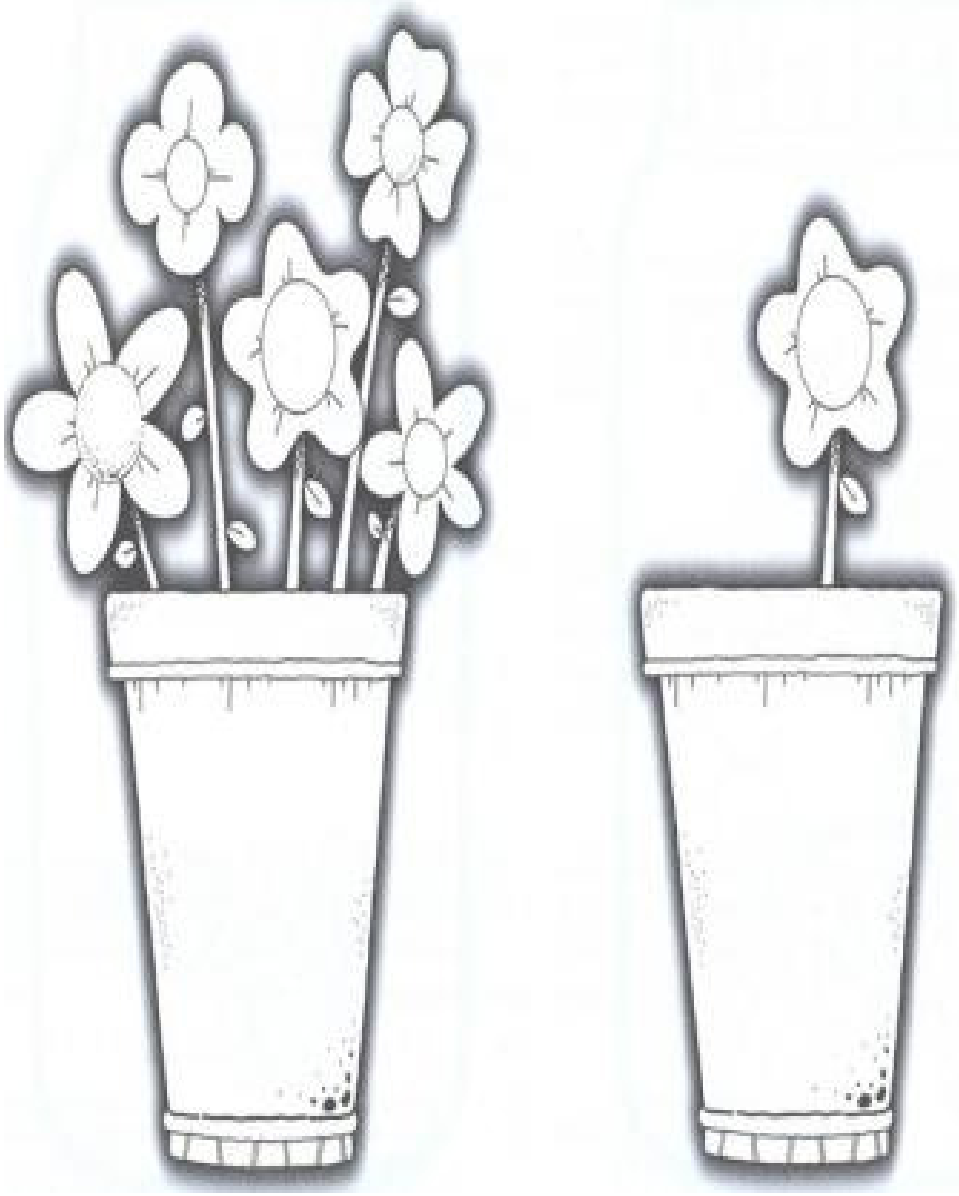

CIRCULE O VASO QUE TEM MAIS FLORES

www.acessaber.com.br

ESCOLA _____DATA:_____/_____/_____

PROF:_____TURMA:_____

NOME:_____

FAÇA UM X NO QUE ACONTECEU ANTES

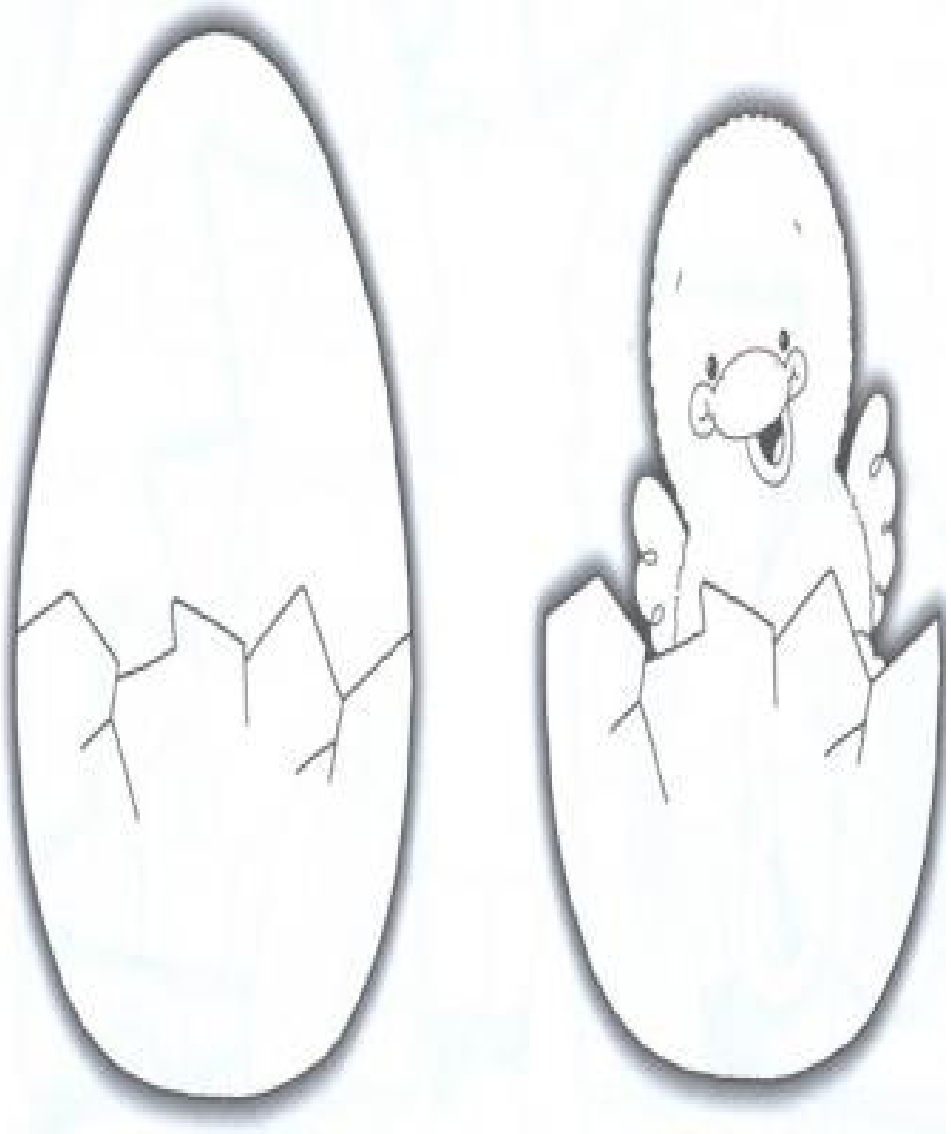

ESCOLA _____DATA:_____/_____/_____

PROF:_____TURMA:_____

NOME:_____

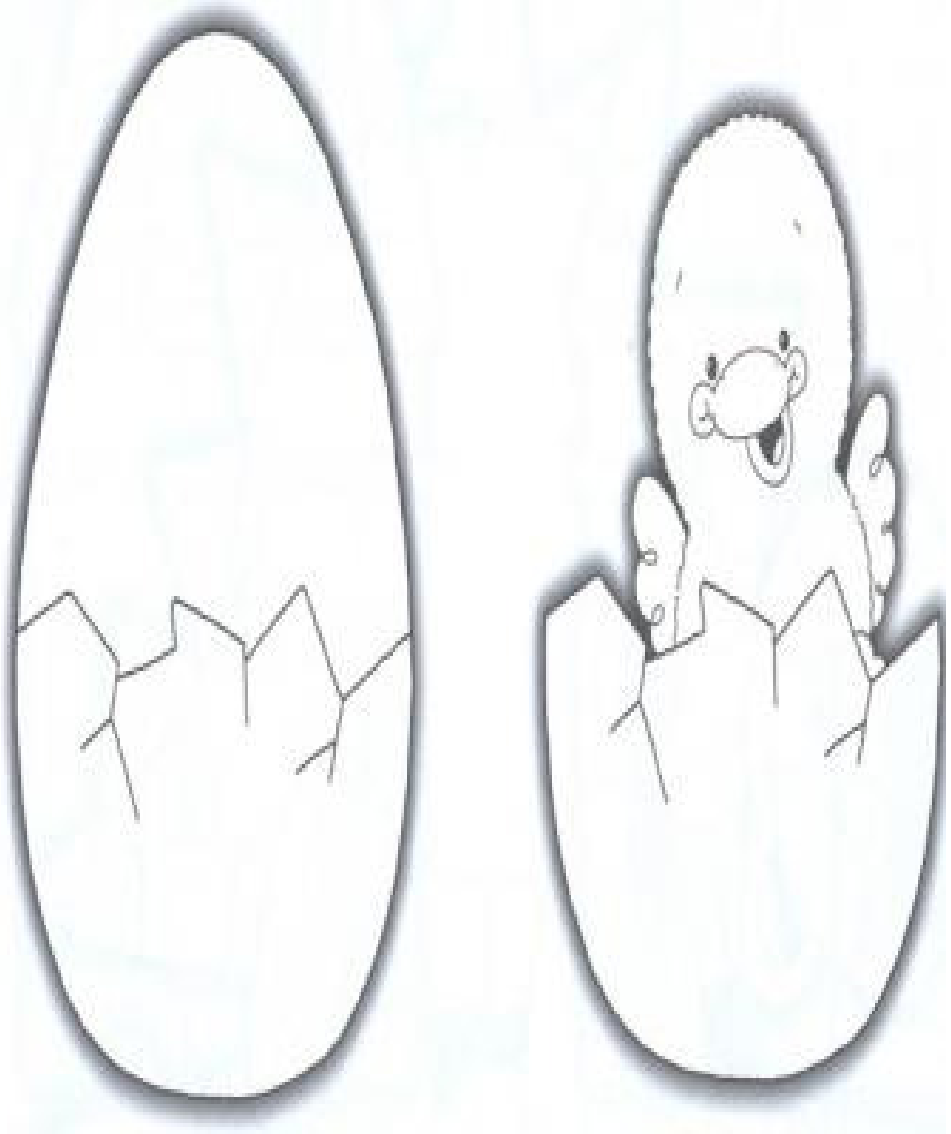

FAÇA UM X NO QUE ACONTECEU ANTES

www.acessaber.com.br

ESCOLA _____DATA:_____/_____/_____

PROF:_____TURMA:_____

NOME:_____

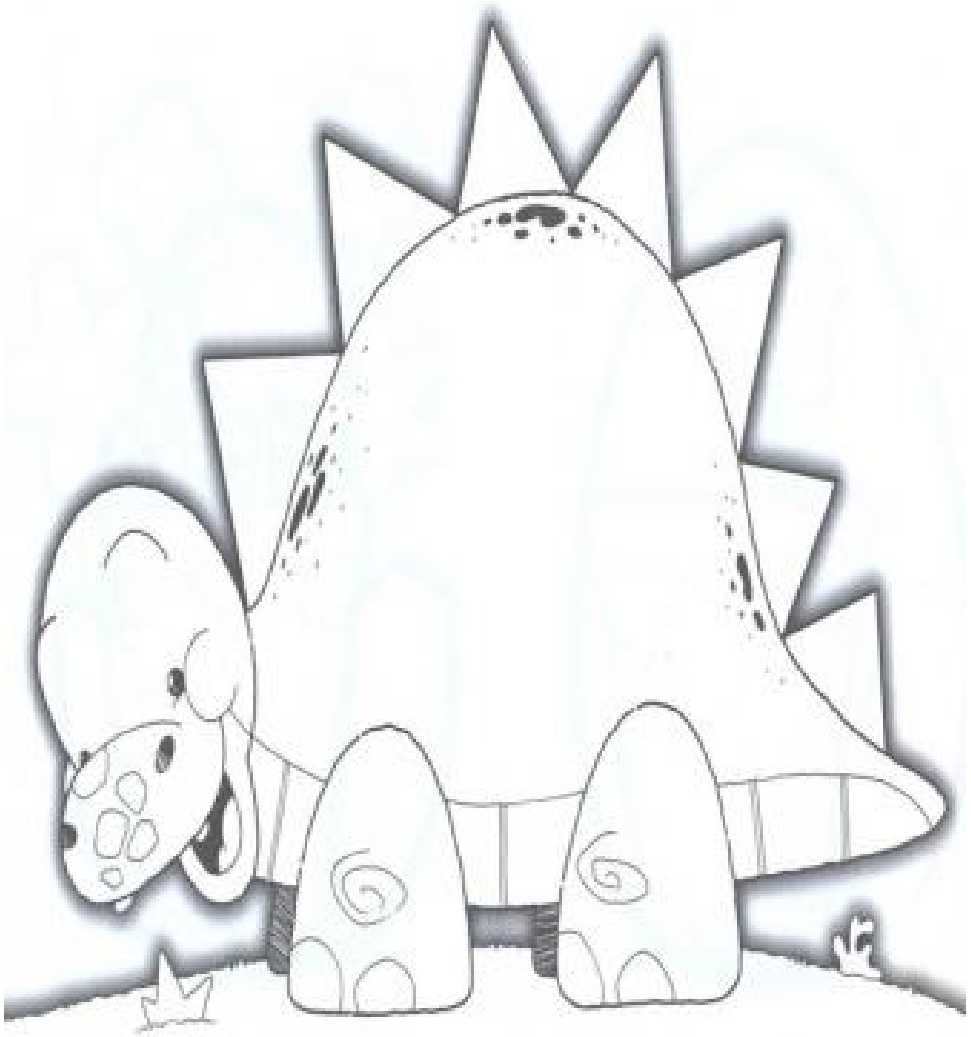

NO CORPO DO DINOSSAURO HÁ MUITOS TRIÂNGULOS

PINTE O PRIMEIRO E O ÚLTIMO DE AZUL

ESCOLA _____DATA:_____/_____/_____

PROF:_____TURMA:_____

NOME:_____

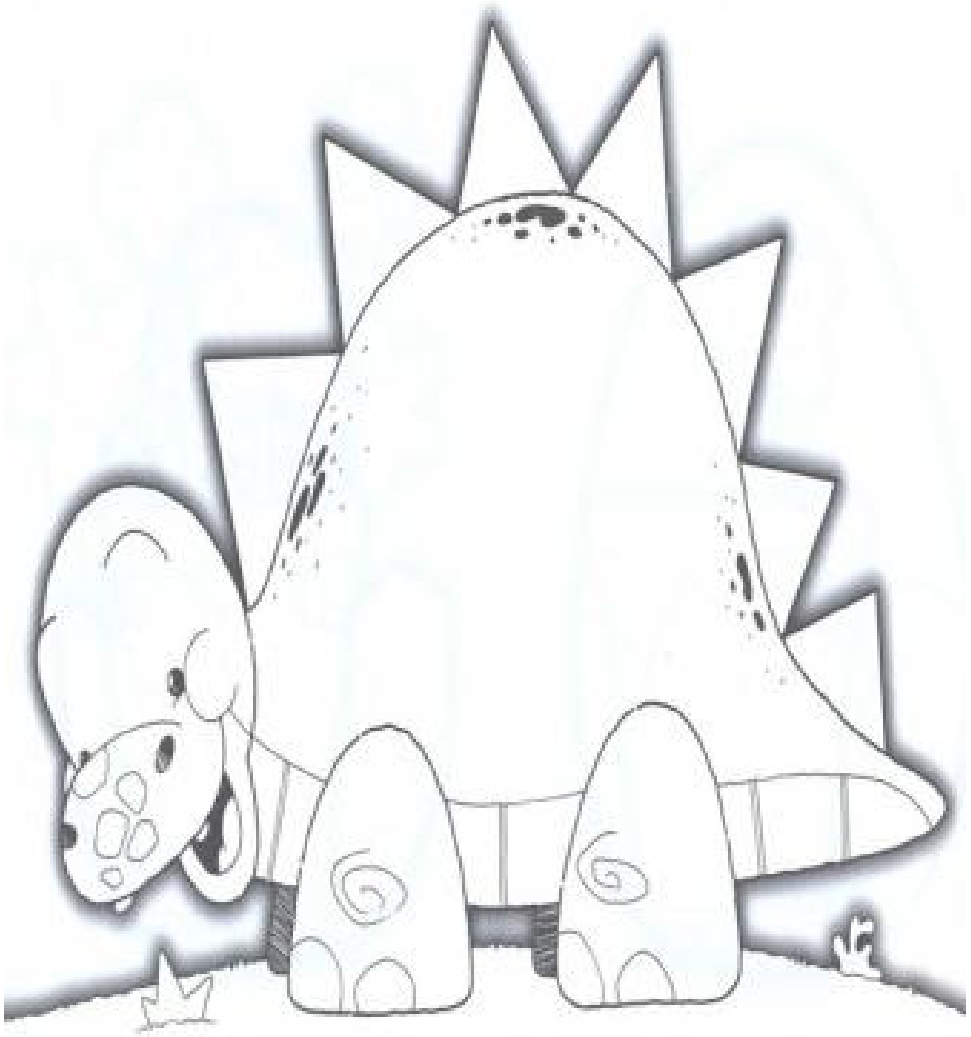

NO CORPO DO DINOSSAURO HÁ MUITOS TRIÂNGULOS

PINTE O PRIMEIRO E O ÚLTIMO DE AZUL

ESCOLA _____DATA:_____/_____/_____

PROF:_____TURMA:_____

NOME:_____

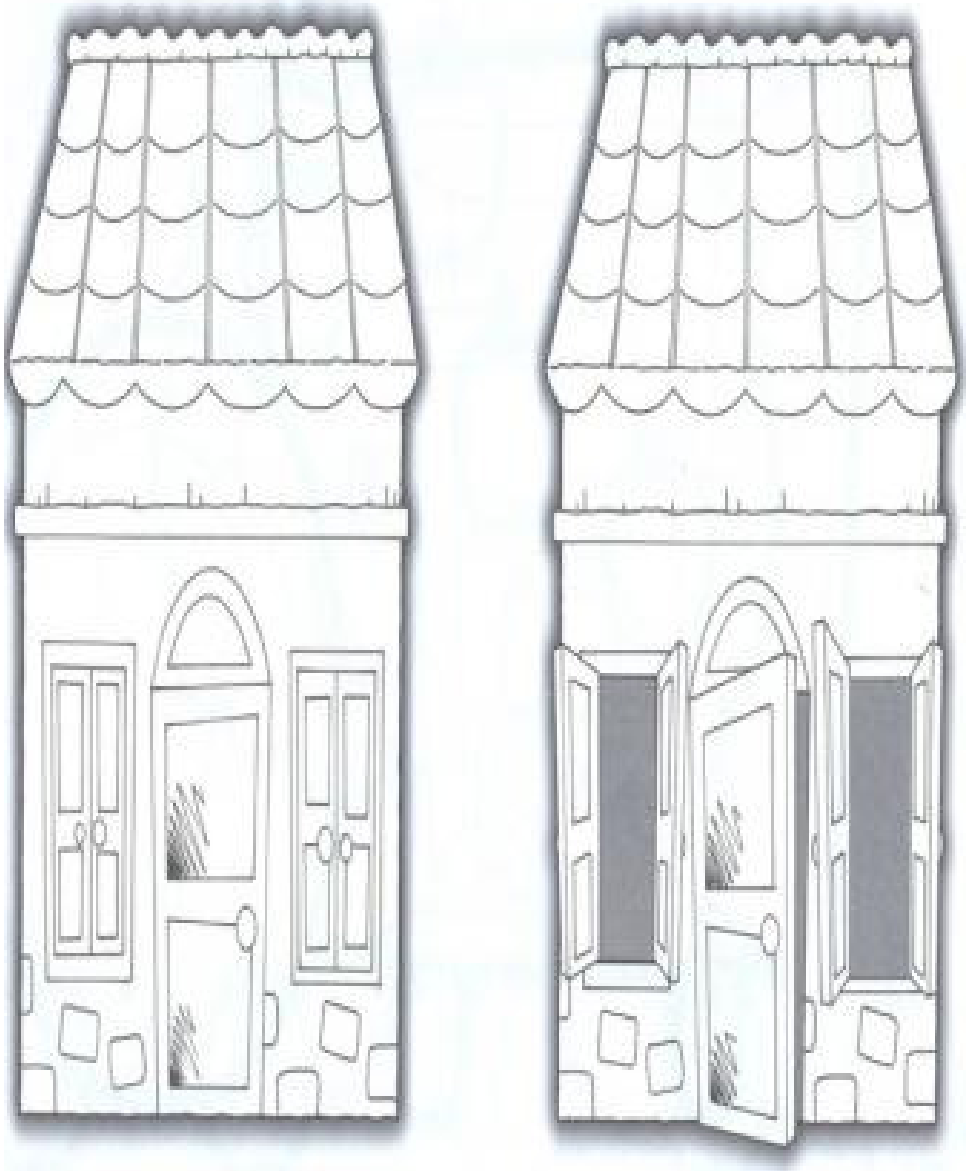

FAÇA UM X NA CASA QUE ESTÁ COM PORTA E JANELAS ABERTAS

ESCOLA _____DATA:_____/_____/_____

PROF:_____TURMA:_____

NOME:_____

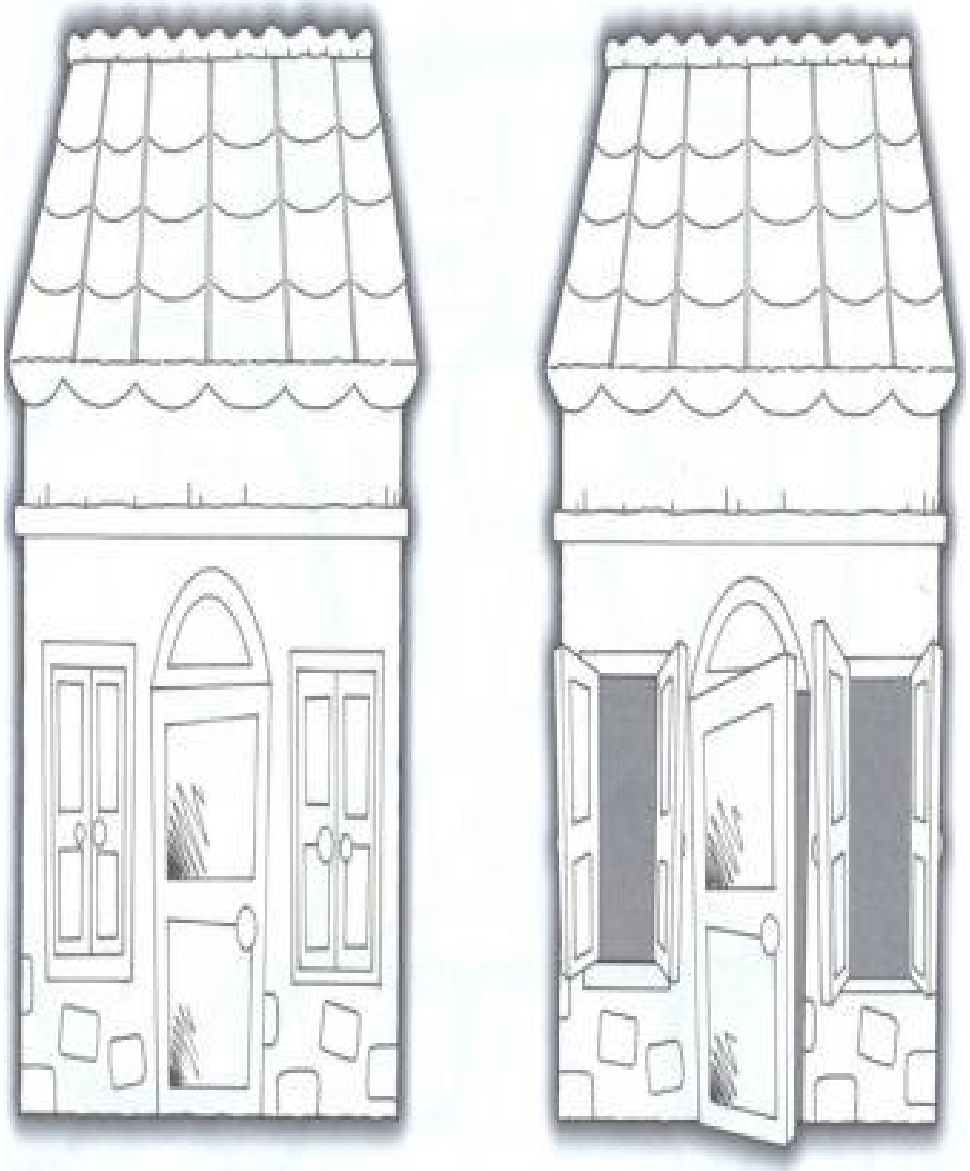

FAÇA UM X NA CASA QUE ESTÁ COM PORTA E JANELAS ABERTAS

www.acessaber.com.br

ESCOLA _____DATA:_____/_____/_____

PROF:_____TURMA:_____

NOME:_____

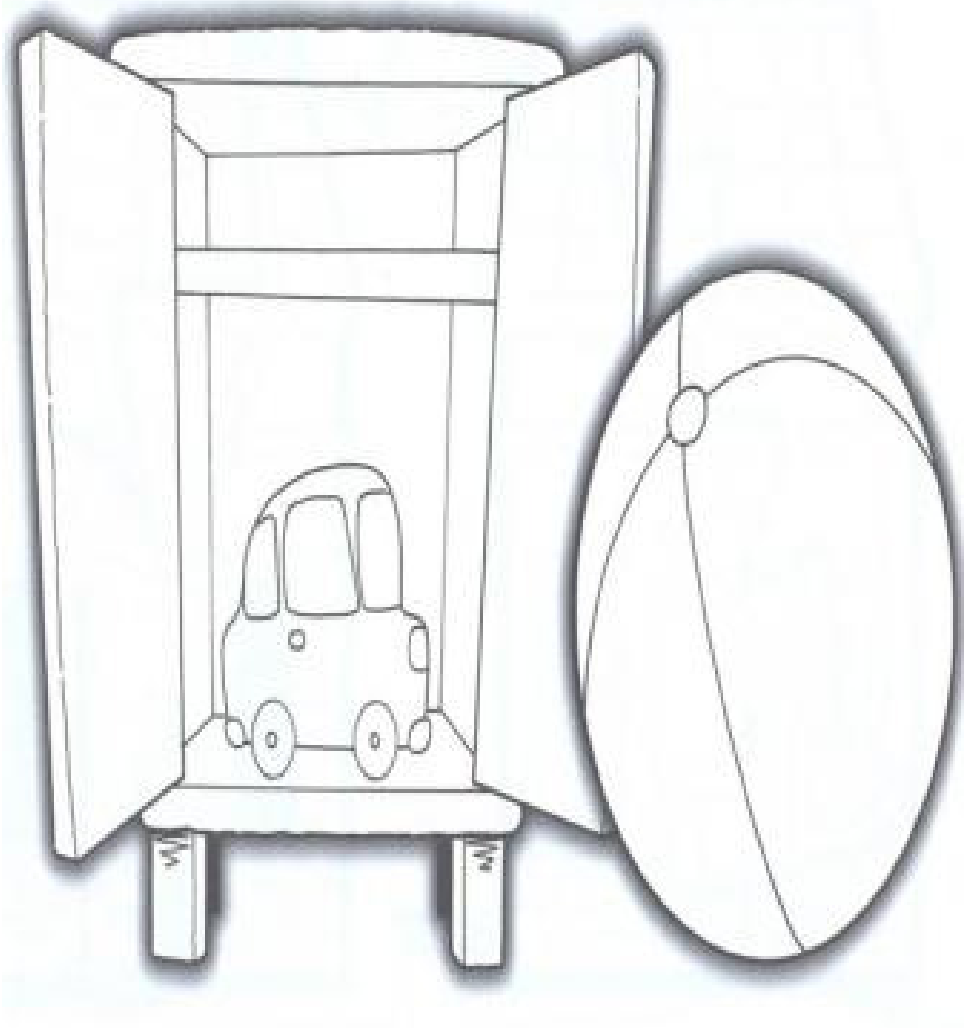

CIRCULE O BRINQUEDO QUE ESTÁ FORA DO ARMÁRIO

ESCOLA _____DATA:_____/_____/_____

PROF:_____TURMA:_____

NOME:_____

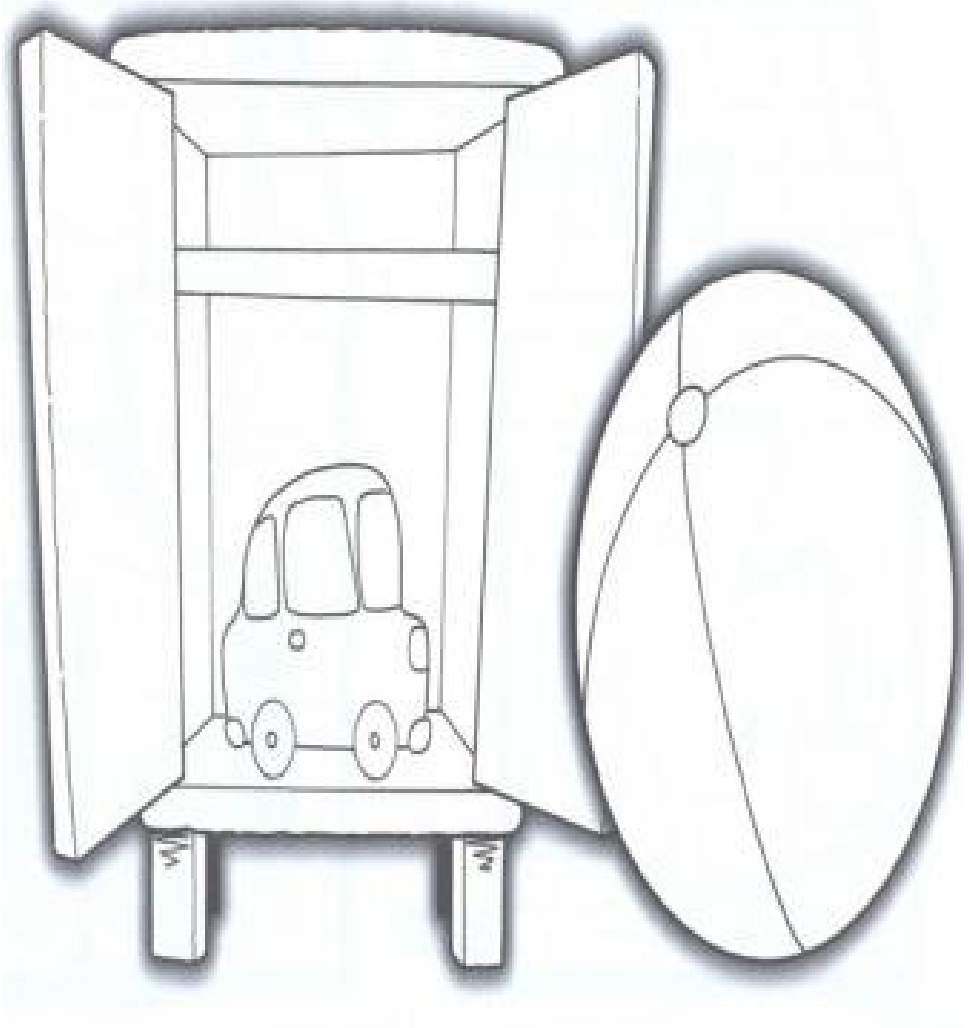

CIRCULE O BRINQUEDO QUE ESTÁ FORA DO ARMÁRIO

www.acessaber.com.br

ESCOLA _____DATA:_____/_____/_____

PROF:_____TURMA:_____

NOME:_____

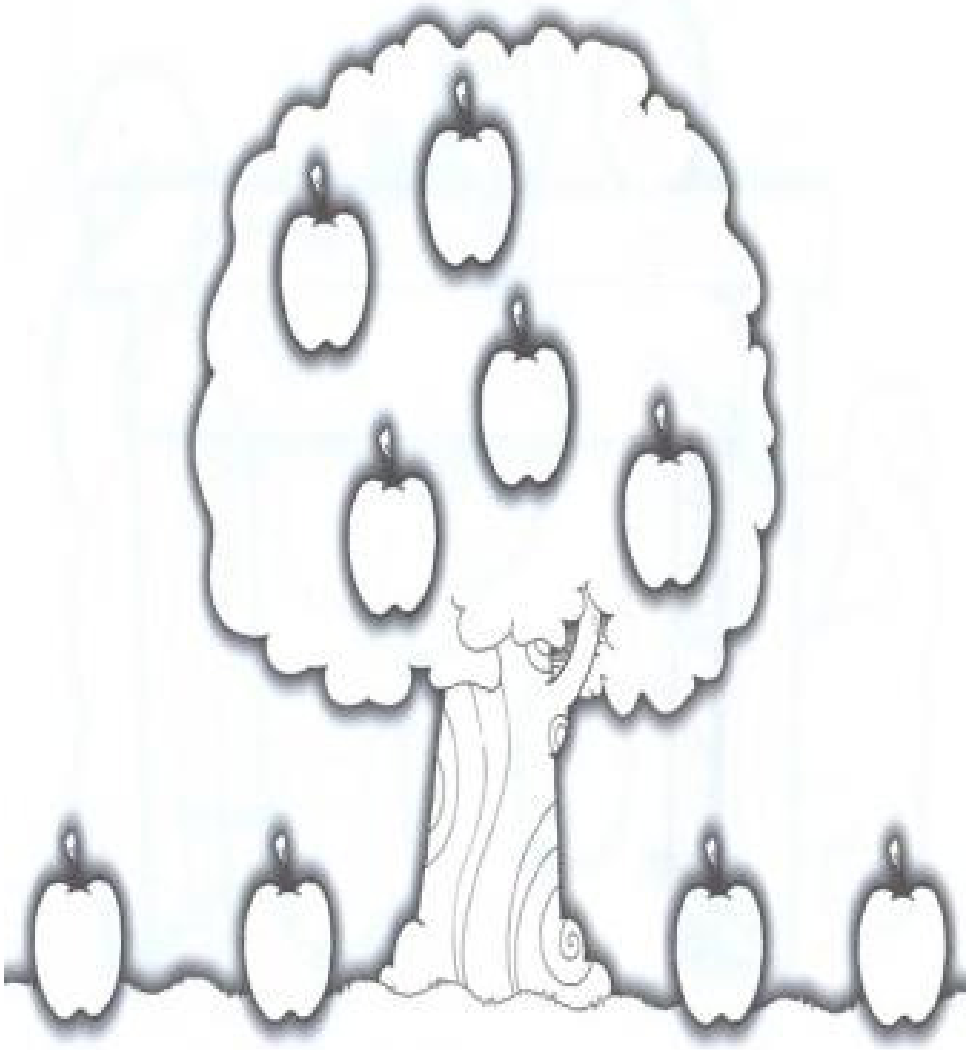

PINTE DE VERDE AS MAÇAS QUE ESTÃO EM CIMA E DE VERMELHO AS QUE ESTÃO EM BAIXO

ESCOLA _____DATA:_____/_____/_____

PROF:_____TURMA:_____

NOME:_____

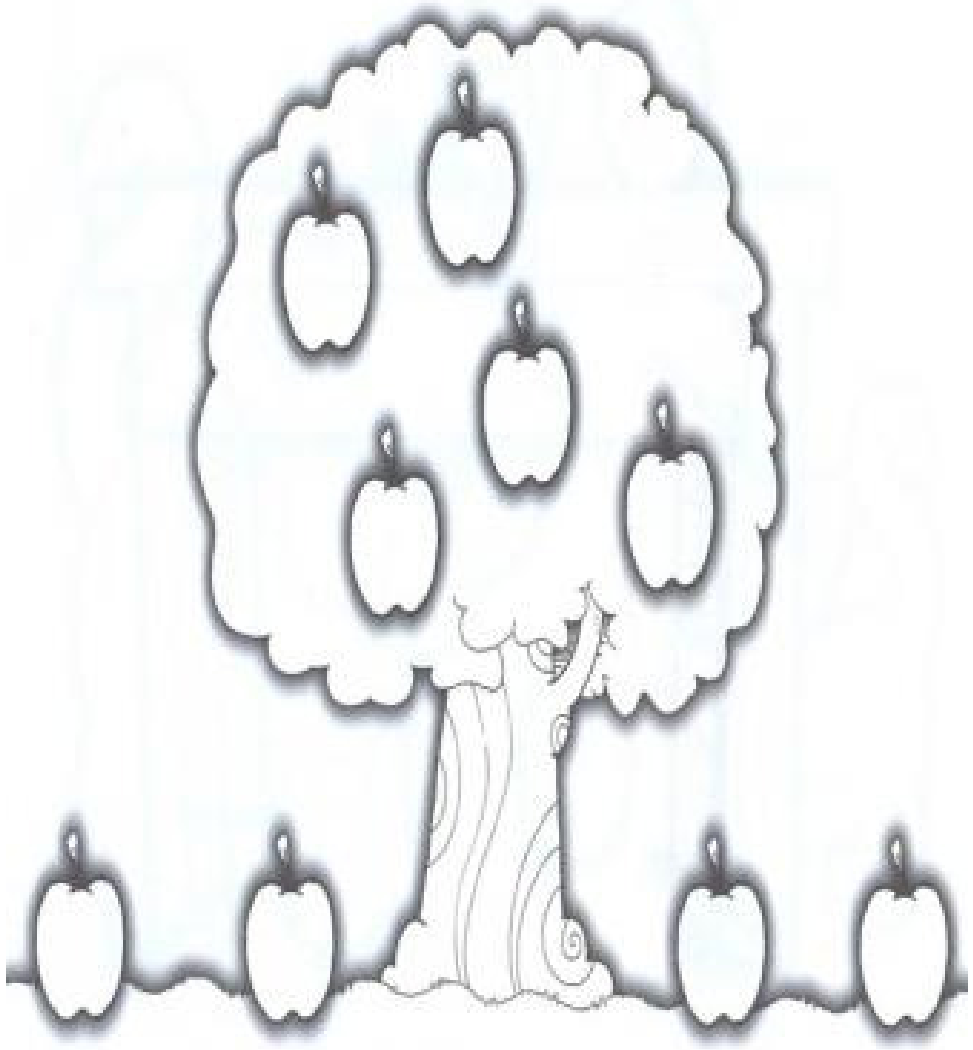

PINTE DE VERDE AS MAÇAS QUE ESTÃO EM CIMA E DE VERMELHO AS QUE ESTÃO EM BAIXO

ESCOLA _____DATA:_____/_____/_____

PROF:_____TURMA:_____

NOME:_____

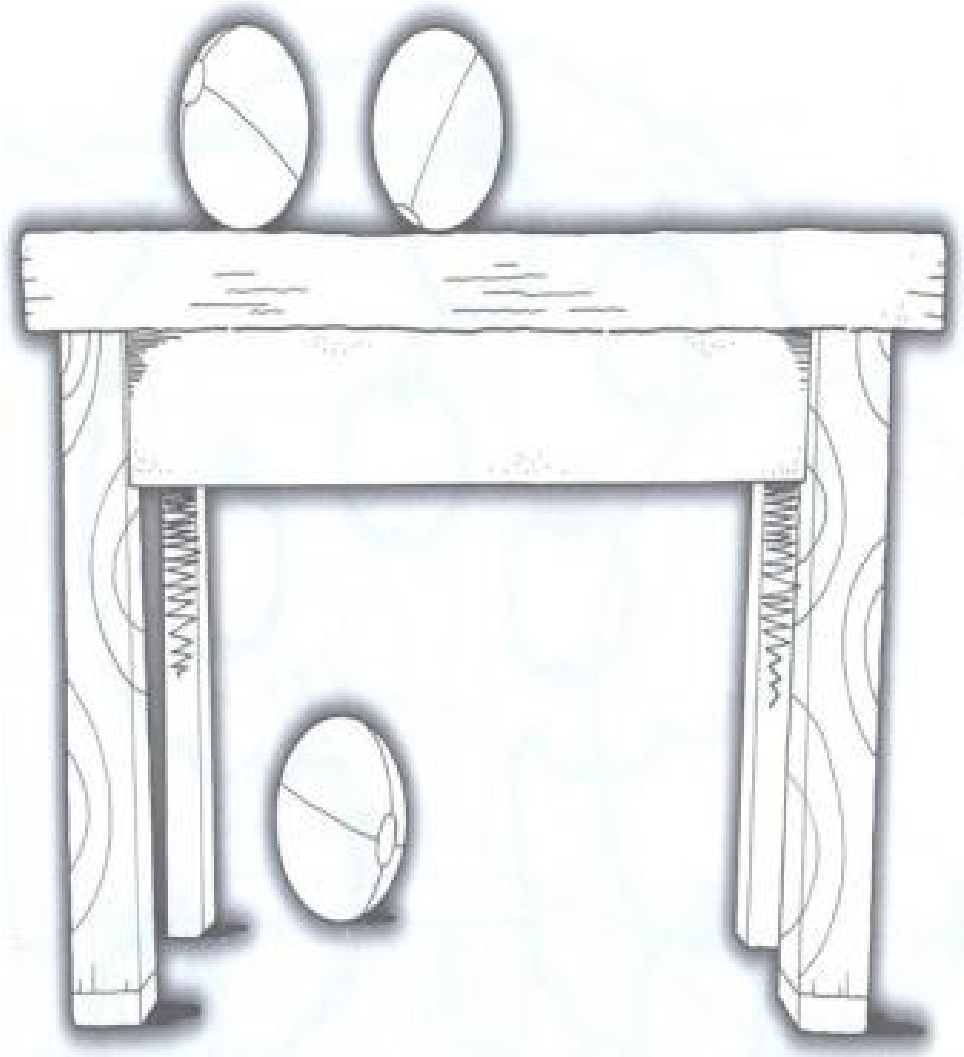

PINTE SOMENTE O QUE ESTA EM CIMA DA MESA

ESCOLA _____DATA:_____/_____/_____

PROF:_____TURMA:_____

NOME:_____

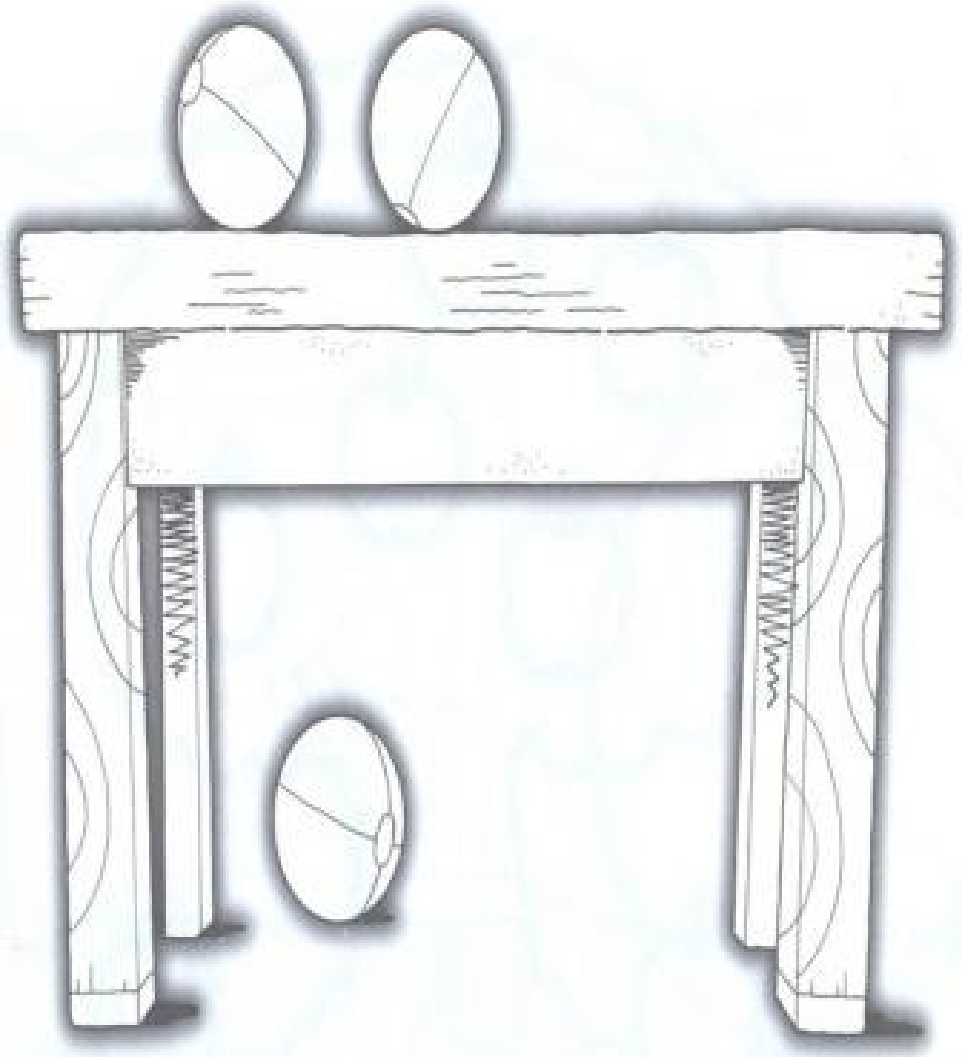

PINTE SOMENTE O QUE ESTA EM CIMA DA MESA

www.acessaber.com.br

ESCOLA _____DATA:_____/_____/_____

PROF:_____TURMA:_____

NOME:_____

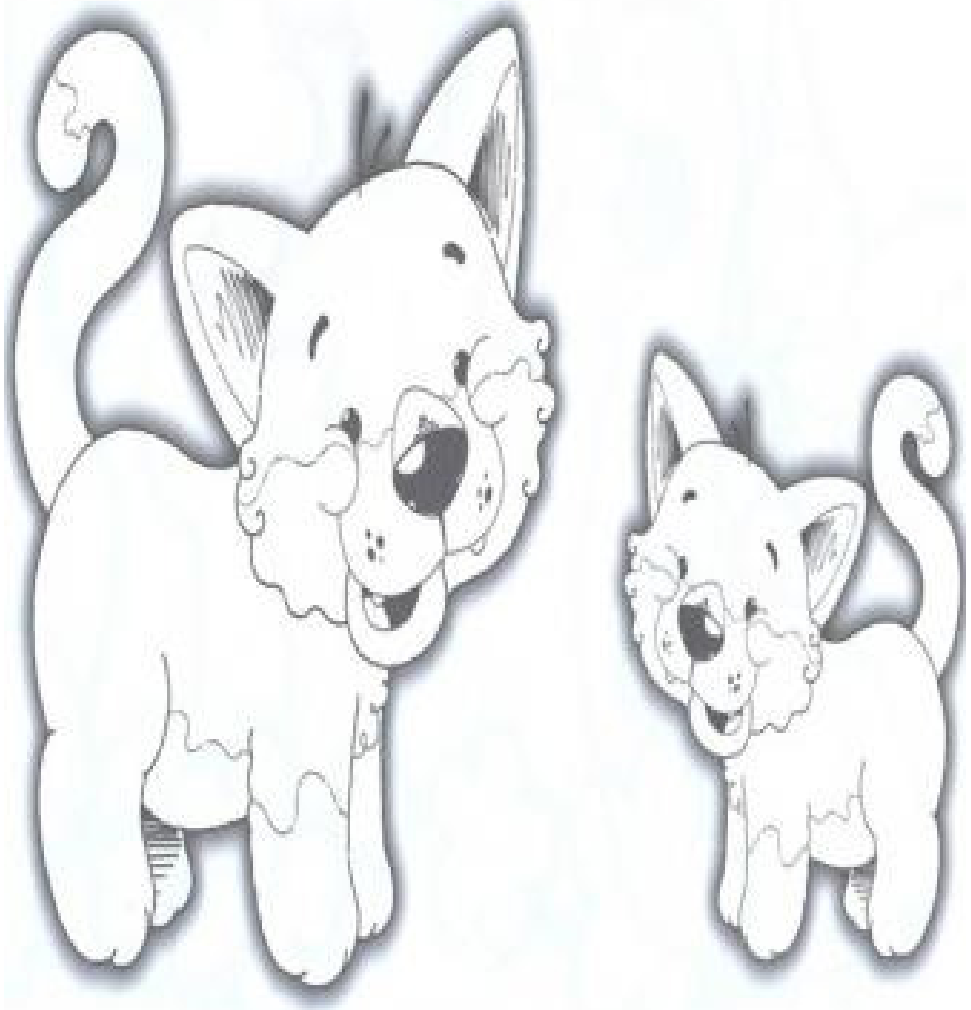

PINTE O GRANDE DE AZUL E O PEQUENO DE VERMELHO

ESCOLA _____DATA:_____/_____/_____

PROF:_____TURMA:_____

NOME:_____

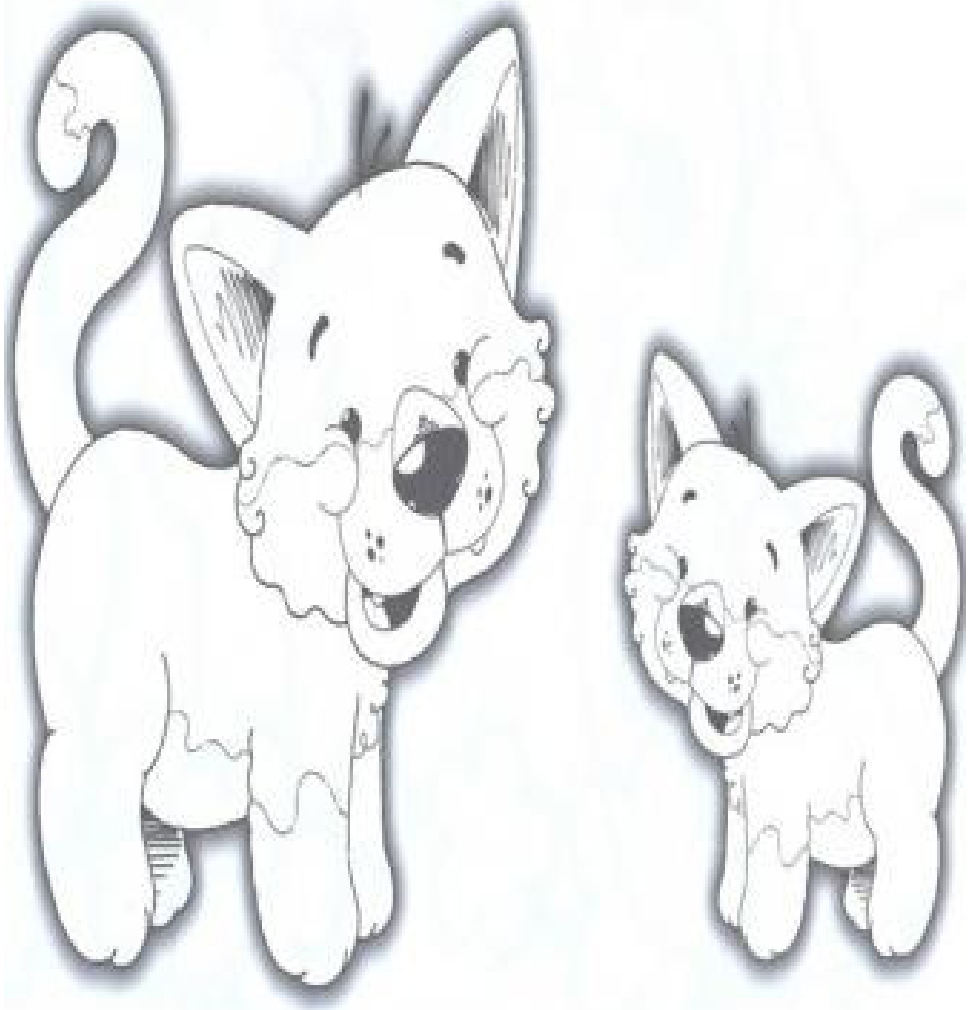

PINTE O GRANDE DE AZUL E O PEQUENO DE VERMELHO

www.acessaber.com.br

ESCOLA _____DATA:_____/_____/_____

PROF:_____TURMA:_____

NOME:_____

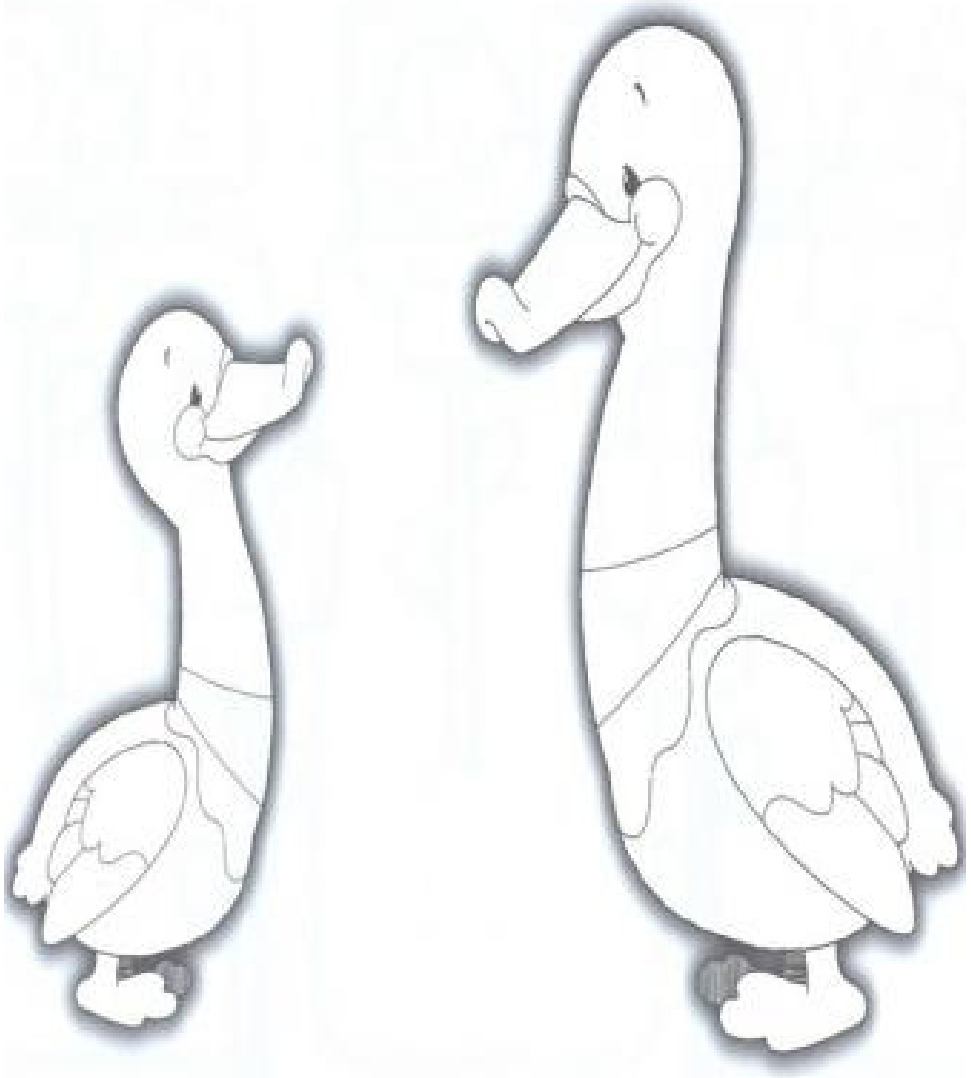

PINTE O GRANDE DE AMARELO E O PEQUENO DE VERMELHO

ESCOLA _____DATA:_____/_____/_____

PROF:_____TURMA:_____

NOME:_____

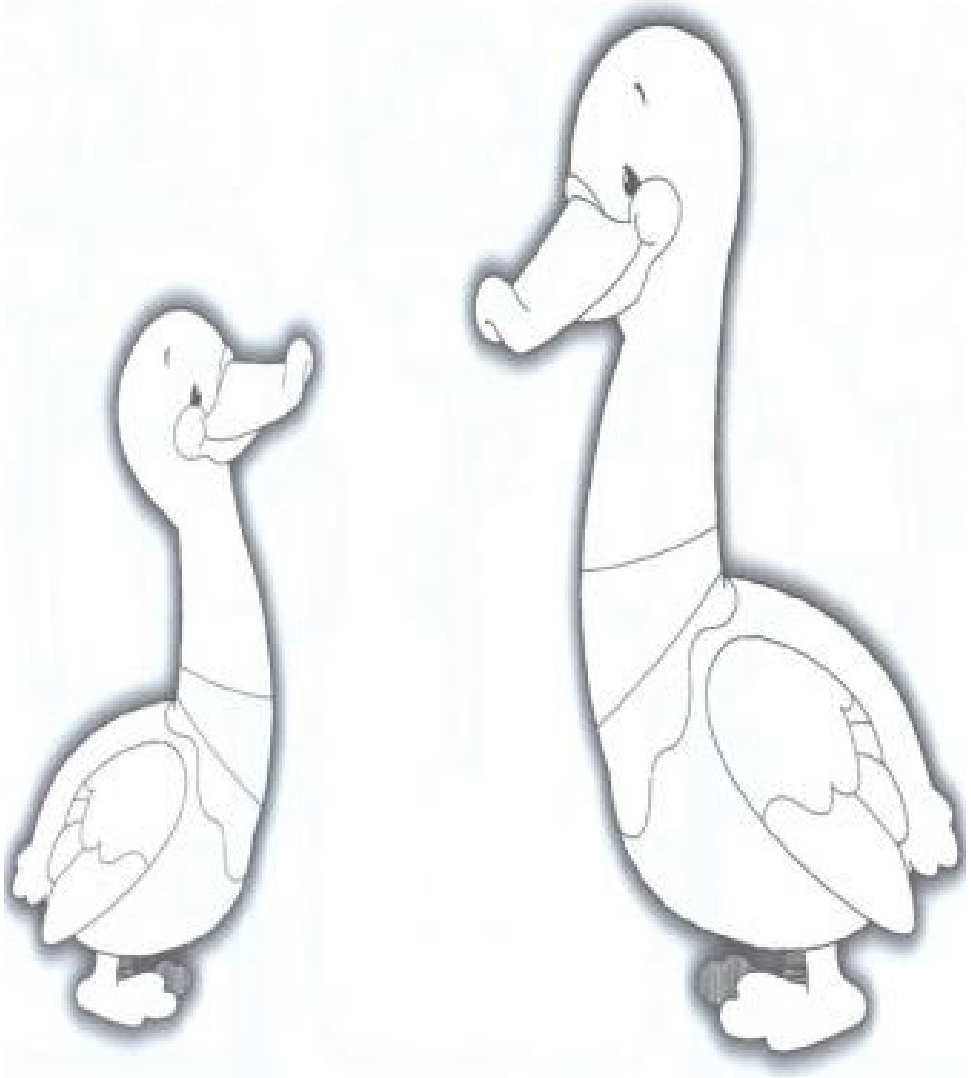

PINTE O GRANDE DE AMARELO E O PEQUENO DE VERMELHO

ESCOLA _____DATA:_____/_____/_____

PROF:_____TURMA:_____

NOME:_____

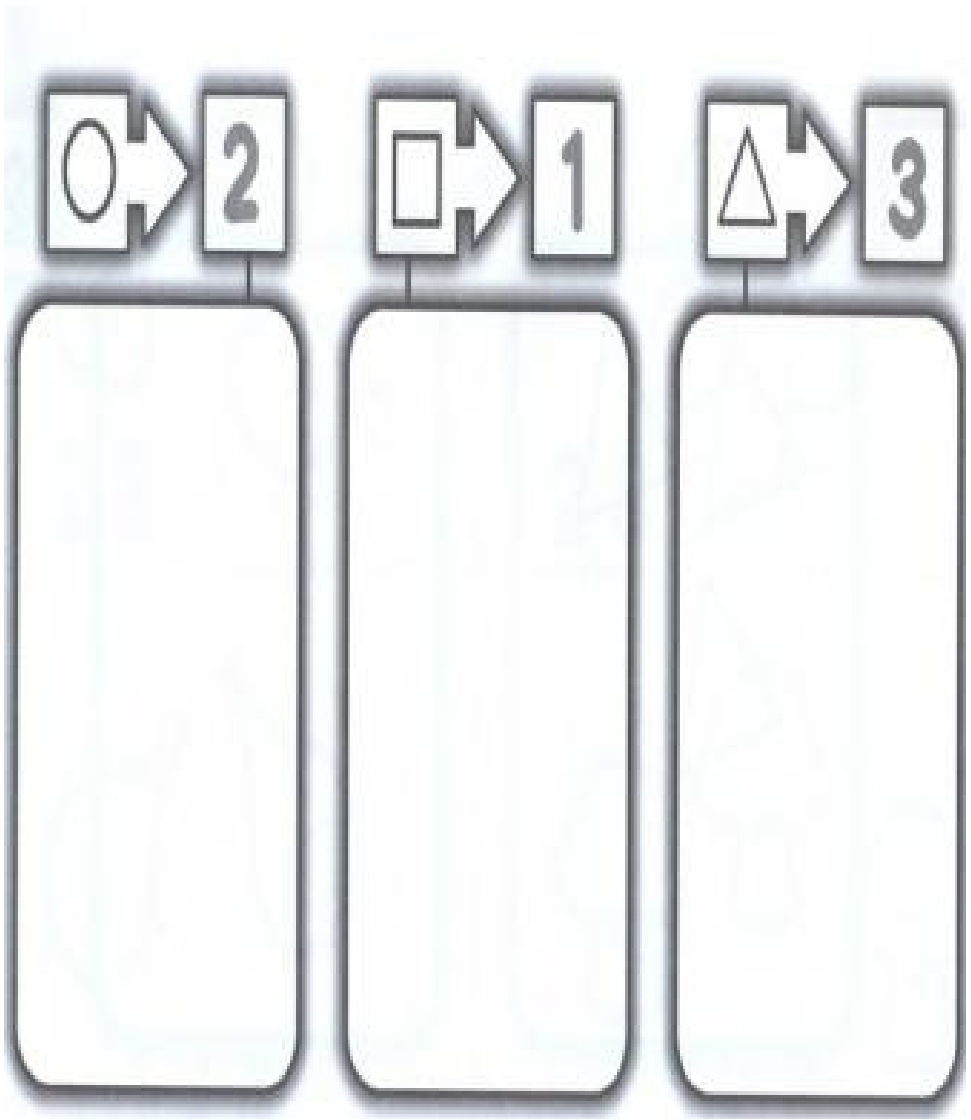

FORME CONJUNTOS COMO SE PEDE

ESCOLA _____DATA:_____/_____/_____

PROF:_____TURMA:_____

NOME:_____

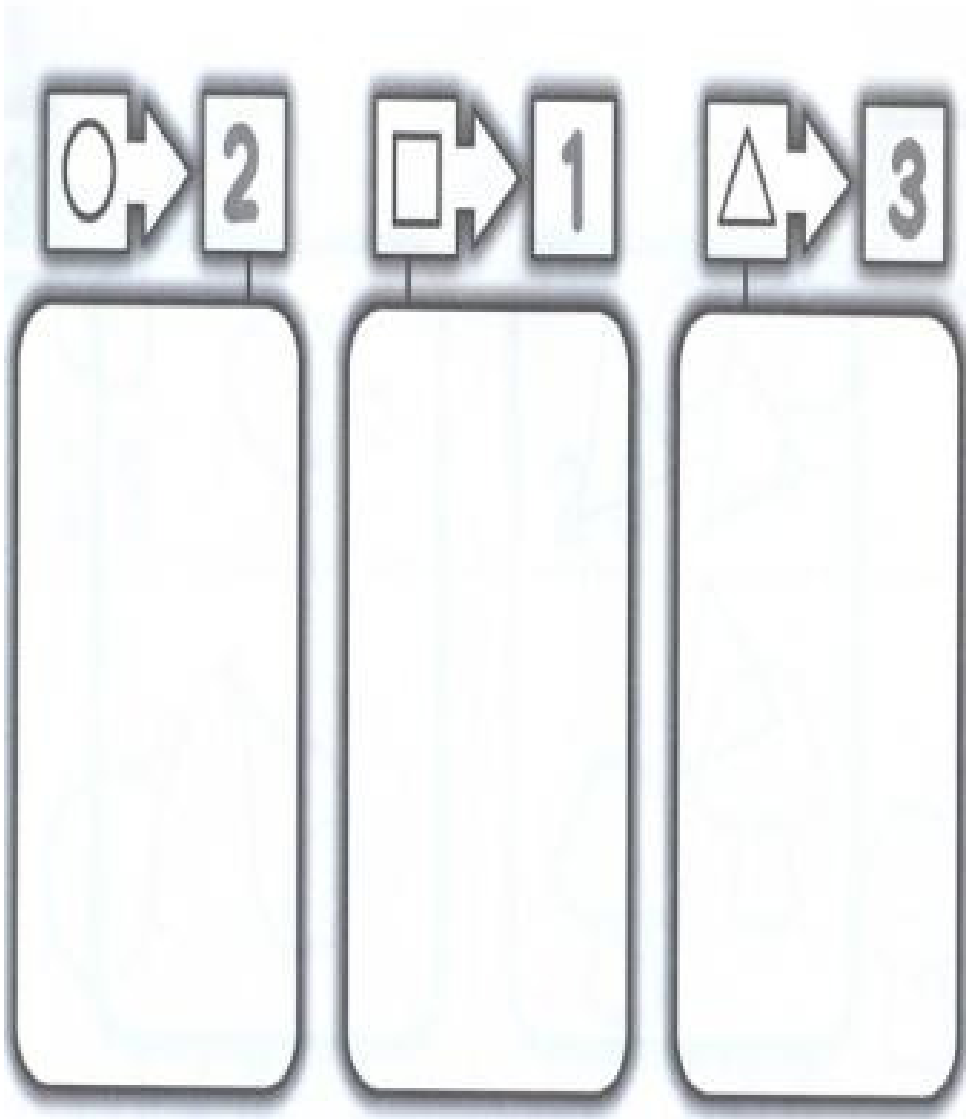

FORME CONJUNTOS COMO SE PEDE

www.acessaber.com.br

ESCOLA _____DATA:_____/_____/_____

PROF:_____TURMA:_____

NOME:_____

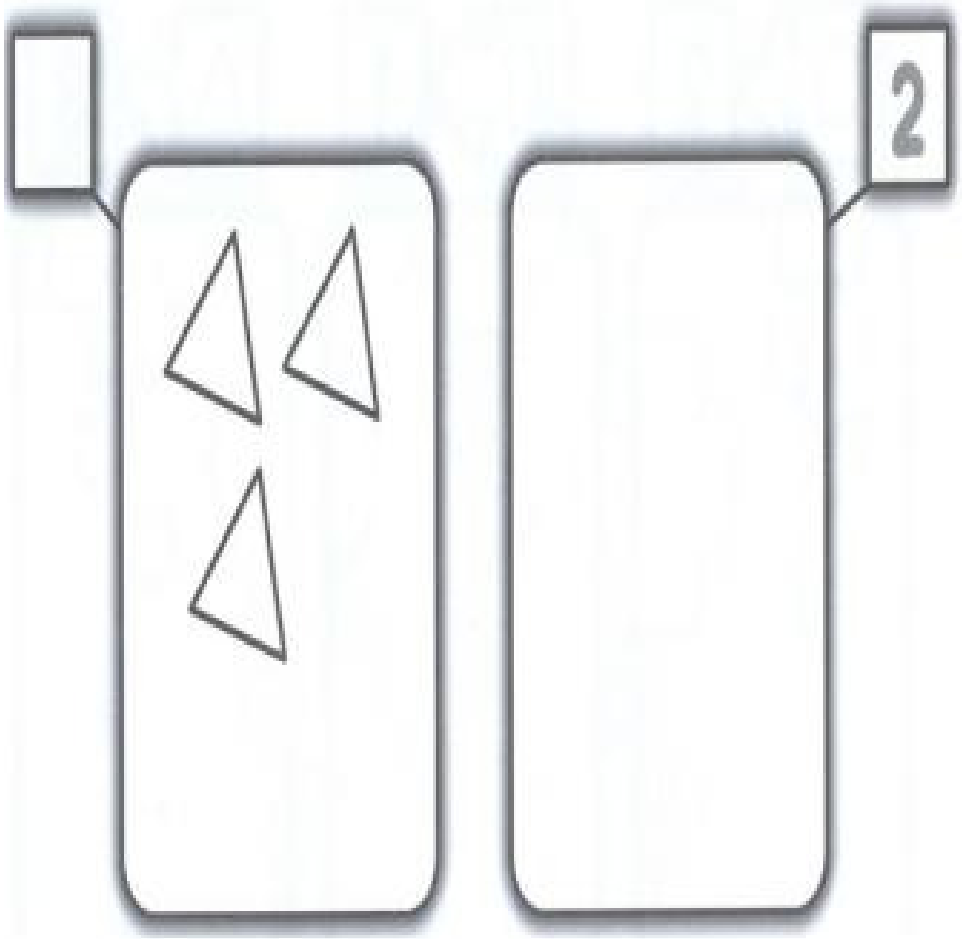

COMPLETE SEGUINDO O CRITÉRIO

ESCOLA _____DATA:_____/_____/_____

PROF:_____TURMA:_____

NOME:_____

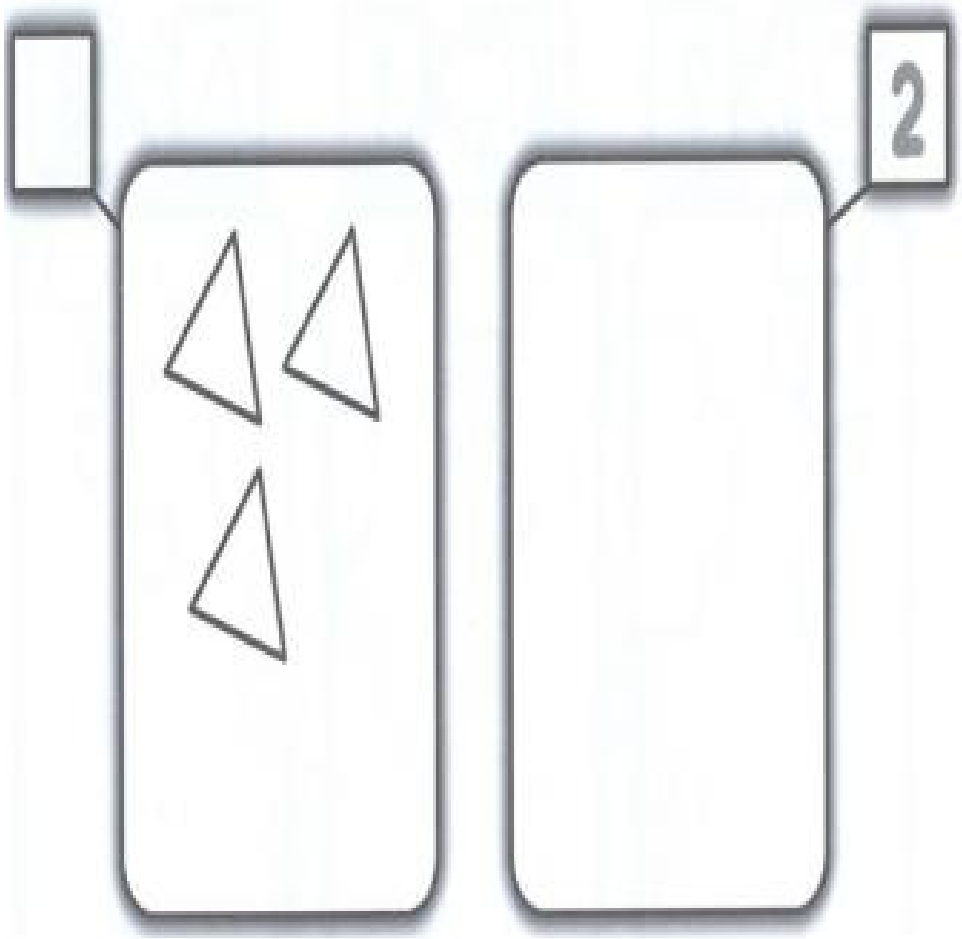

COMPLETE SEGUINDO O CRITÉRIO

www.acessaber.com.br

ESCOLA _____DATA:_____/_____/_____

PROF:_____TURMA:_____

NOME:_____

CIRCULE O NÚMERO QUE INDICA A QUANTIDADE DE CADA CONJUNTO

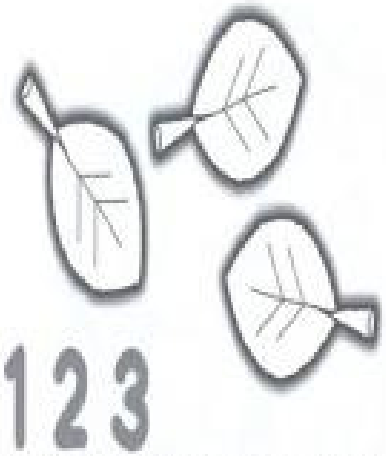

123

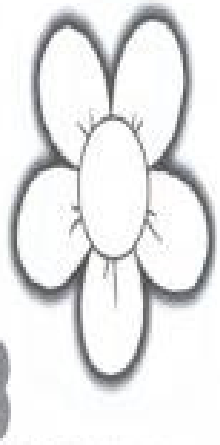

123

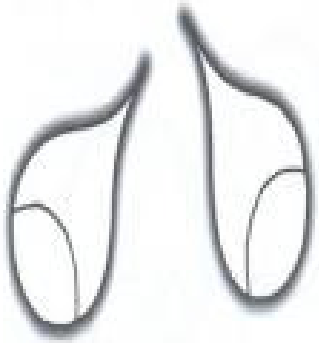

123

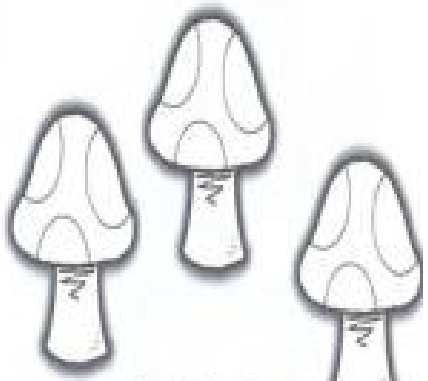

123

ESCOLA _____DATA:_____/_____/_____

PROF:_____TURMA:_____

NOME:_____

CIRCULE O NÚMERO QUE INDICA A QUANTIDADE DE CADA CONJUNTO

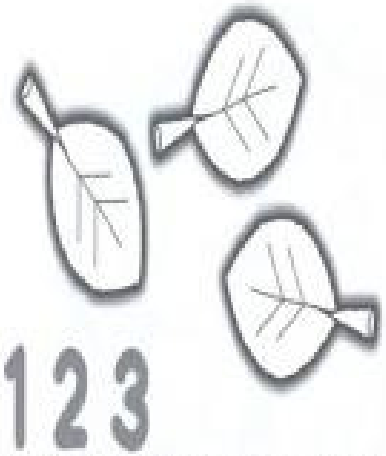

123

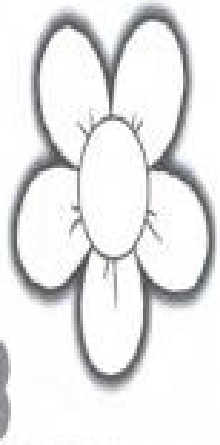

123

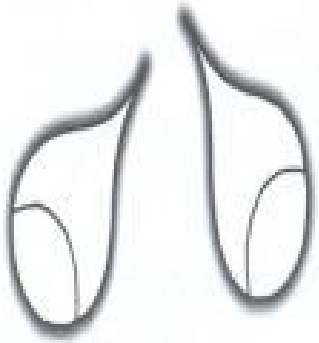

123

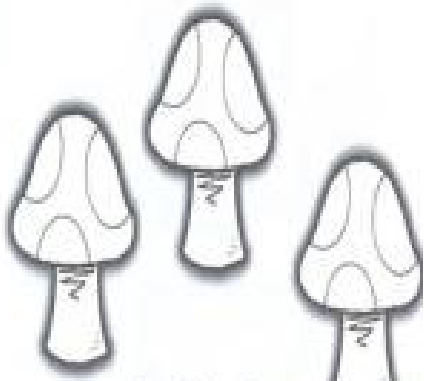

123

www.acessaber.com.br

ESCOLA _____DATA:_____/_____/_____

PROF:_____TURMA:_____

NOME:_____

PINTE A ROUPA DE INVERNO

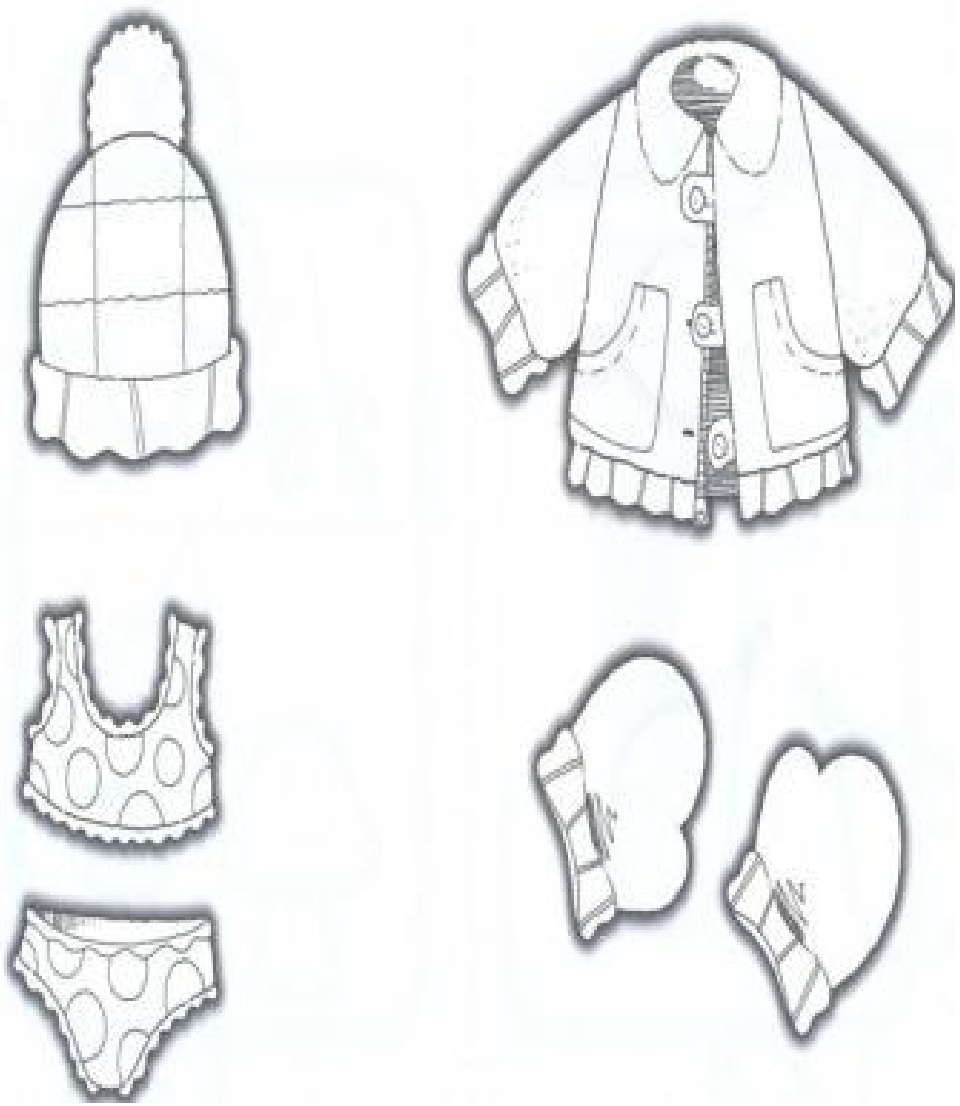

ESCOLA _____DATA:_____/_____/_____

PROF:_____TURMA:_____

NOME:_____

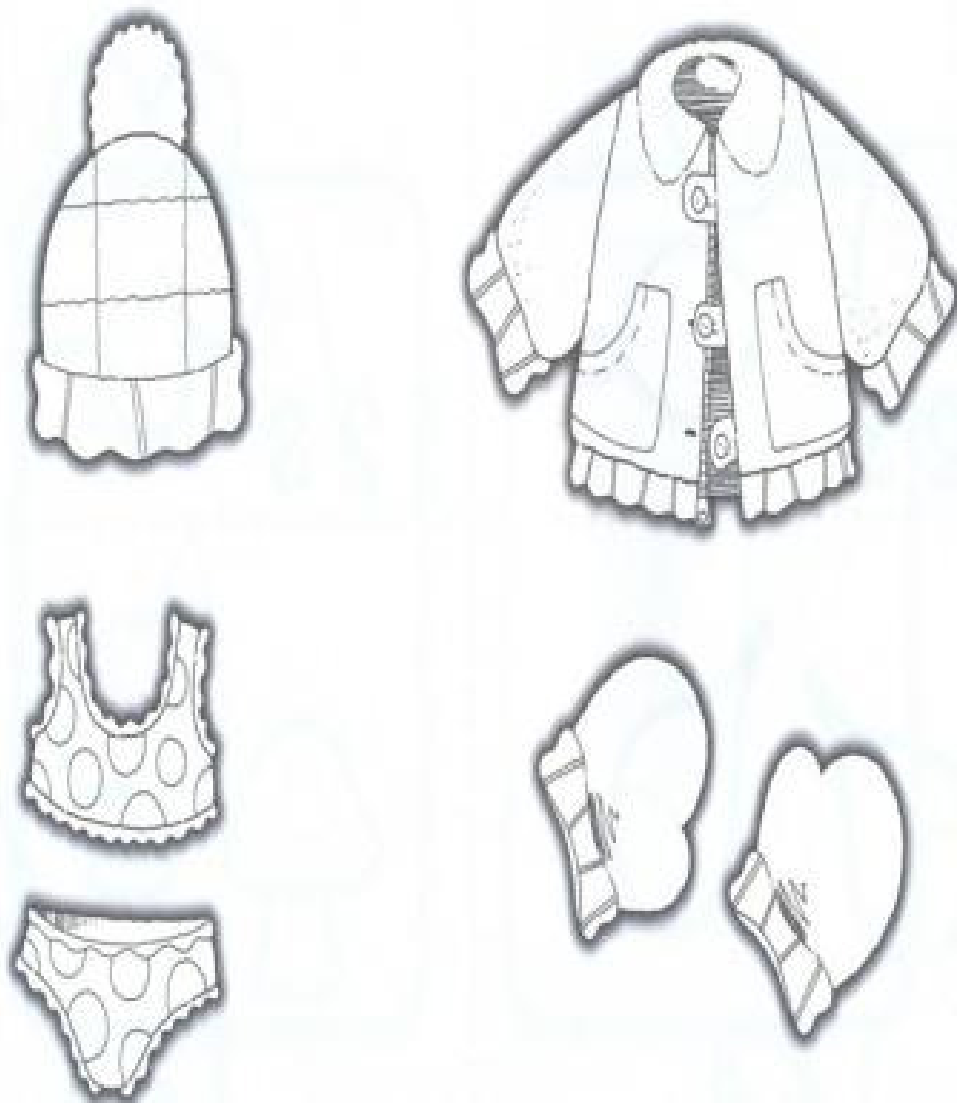

PINTE A ROUPA DE INVERNO

www.acessaber.com.br

ESCOLA _____DATA:_____/_____/_____

PROF:_____TURMA:_____

NOME:_____

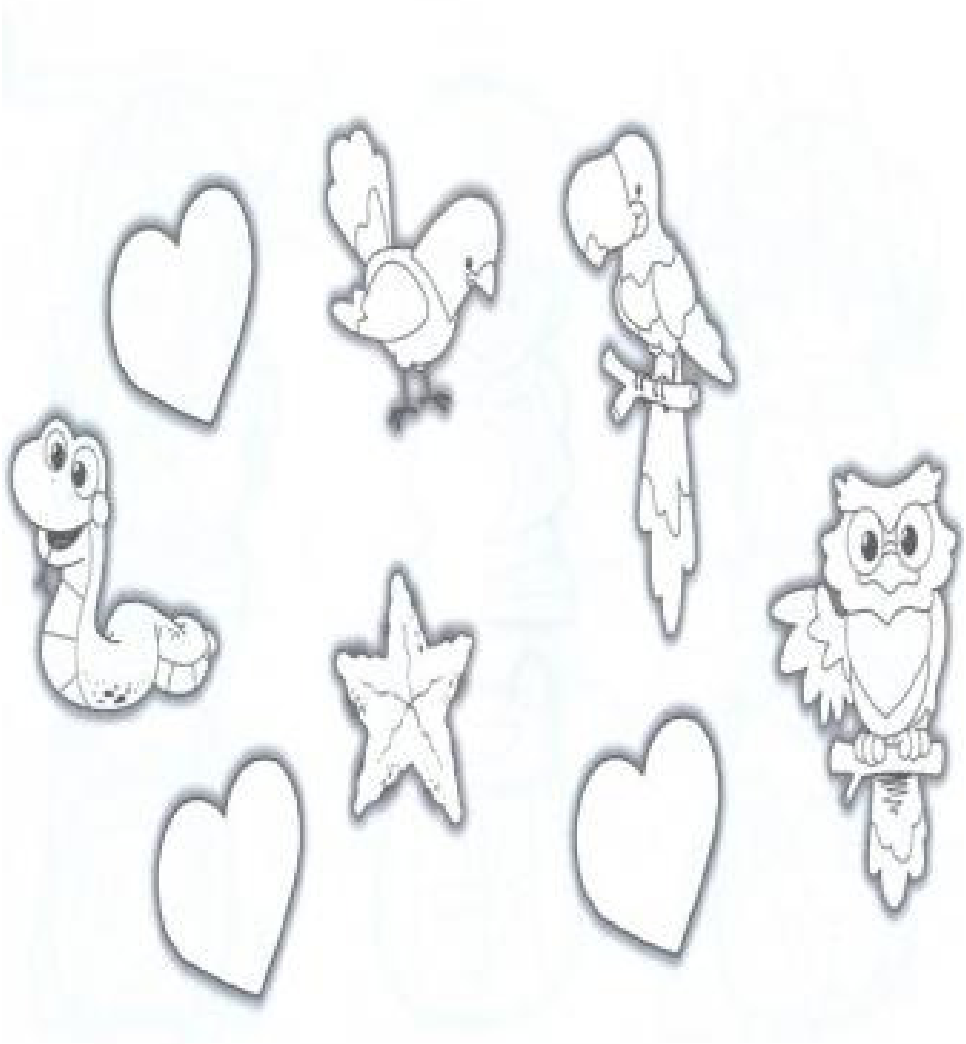

CIRCULE OS ANIMAIS QUE TEM PENAS

ERROR: undefined
OFFENDING COMMAND: ‘~

STACK: